Name _____ Date _____

Button Word Problems

Show or tell how to solve each problem.
Write a number sentence.

1.

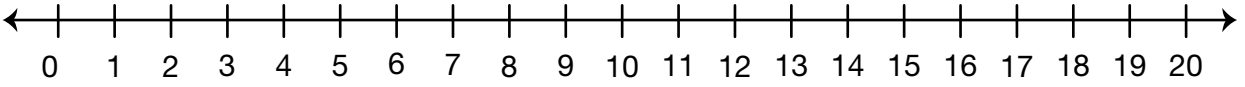

Carla had 7 medium buttons. Kathy gave her more medium buttons. Now Carla has 11 medium buttons. How many buttons did Kathy give to Carla?

Number sentence _____

2.

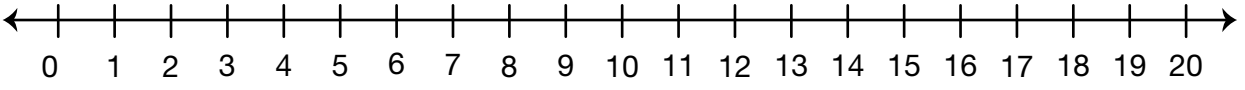

Miguel had some large buttons. Romesh gave him 4 more. Now he has 13 large buttons. How many large buttons did he have before Romesh gave him more?

Number sentence _____

Copyright © Kendall Hunt Publishing Company

Name _____ Date _____

3.

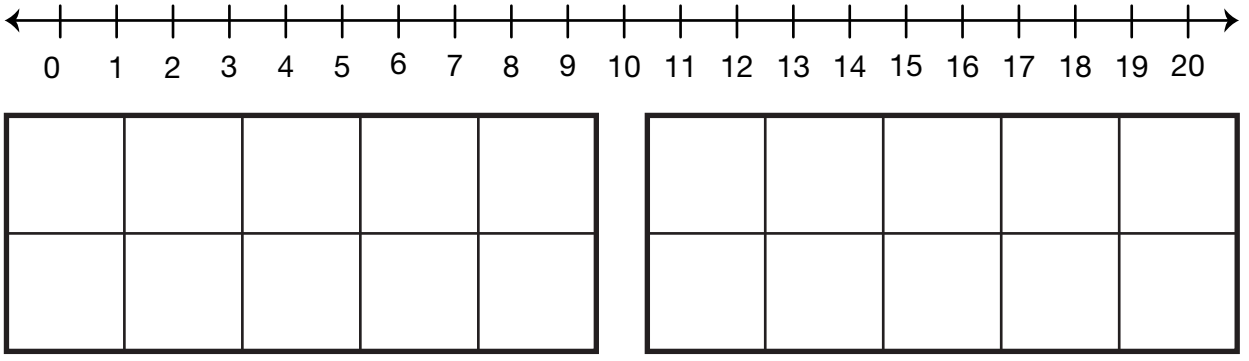

Julie had 6 small buttons before Mara gave her a handful of small buttons. Now Julie has 11 small buttons. How many buttons did Mara give her?

Number sentence _____

4.

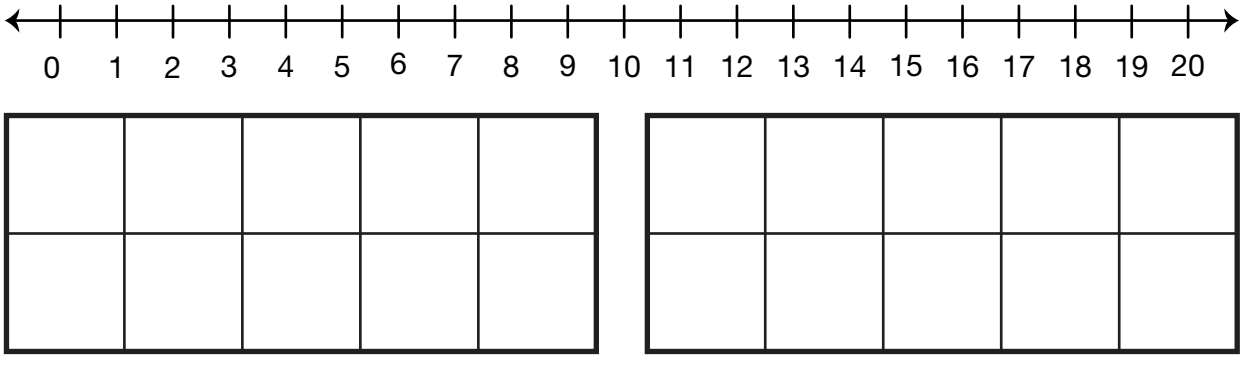

There are 7 medium buttons in Michael's handful. He finds more medium buttons on the floor. Now he has 10 medium buttons. How many medium buttons did he find on the floor?

Number sentence _____

Copyright © Kendall Hunt Publishing Company

Name _____ Date _____

5.

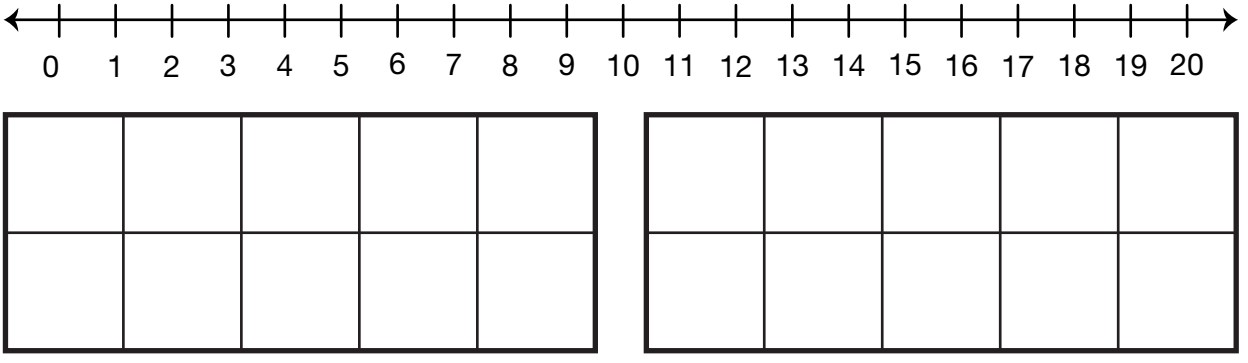

Kathy made a bar on her graph for the large buttons in her handful. She found 3 more under her paper. Now she has to change her bar graph to show 12 large buttons. How many large buttons did Kathy have before she found more?

Number sentence _____

6.

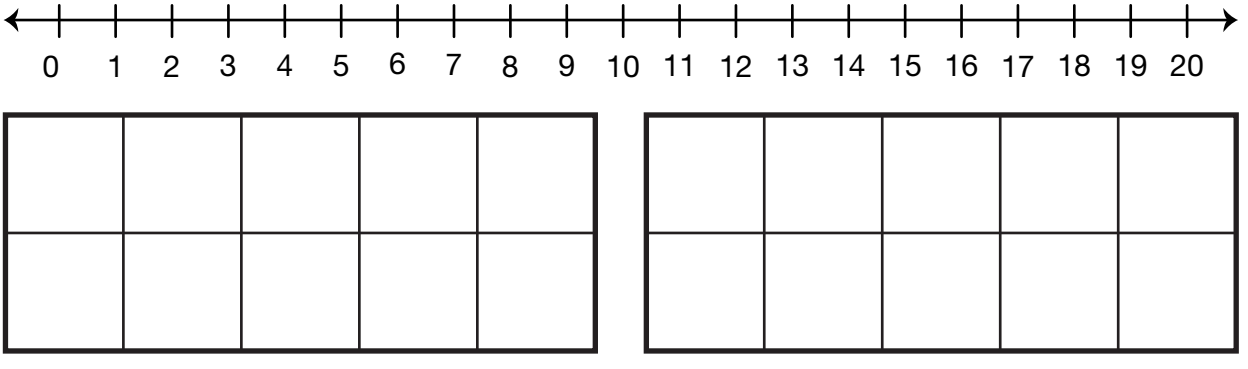

Chris and Peter had some small buttons. Miguel gave them 8 more. Now they have 16 small buttons. How many did they have at first?

Number sentence _____

Copyright © Kendall Hunt Publishing Company