Name _____ Date _____

Zoo Gift Shop: Animal Figures

Homework

Dear Family Member:

Help your child read the problems. Ask him or her to show you how to solve the problems using the *200 Chart*.

Thank you.

Solve the problem using the animal prices and the *200 Chart.*

1. How much will a frog and a wolf cost?

Number sentence _____

2. You have 75¢. Choose two animals to buy. How much will they cost?

Animals: _____

Number sentence _____

3. If you give the clerk 75¢ to pay for these two animals, how much change will you get?

Number sentence _____

4. How much will an elephant and a monkey cost?

Number sentence _____

5. How much will a penguin, a pig, and a sheep cost?

Number sentence _____

Copyright © Kendall Hunt Publishing Company

Name _____ Date _____

Zoo Gift Shop: Animal Figures

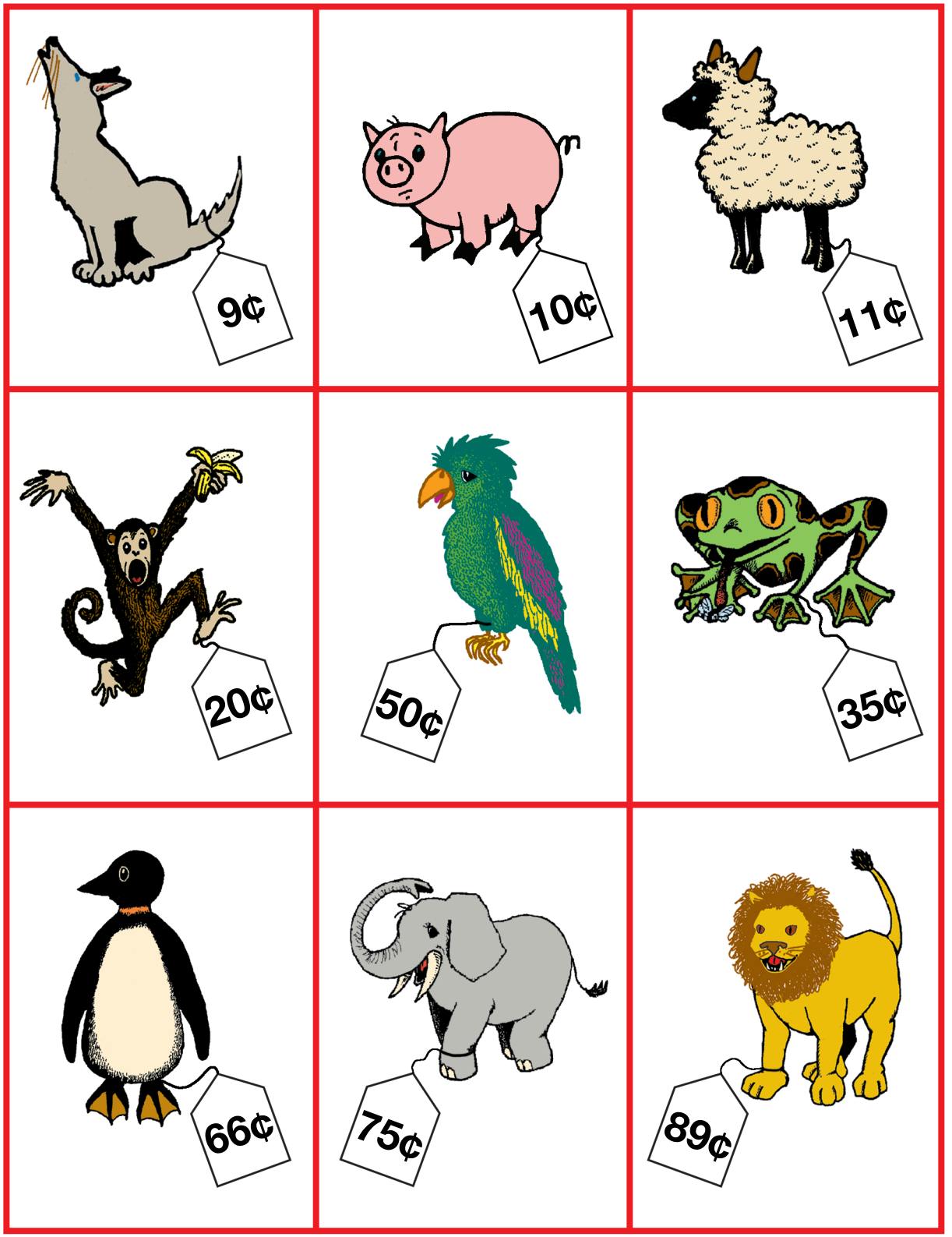

Copyright © Kendall Hunt Publishing Company

Name _____ Date _____

Number Line 0-40

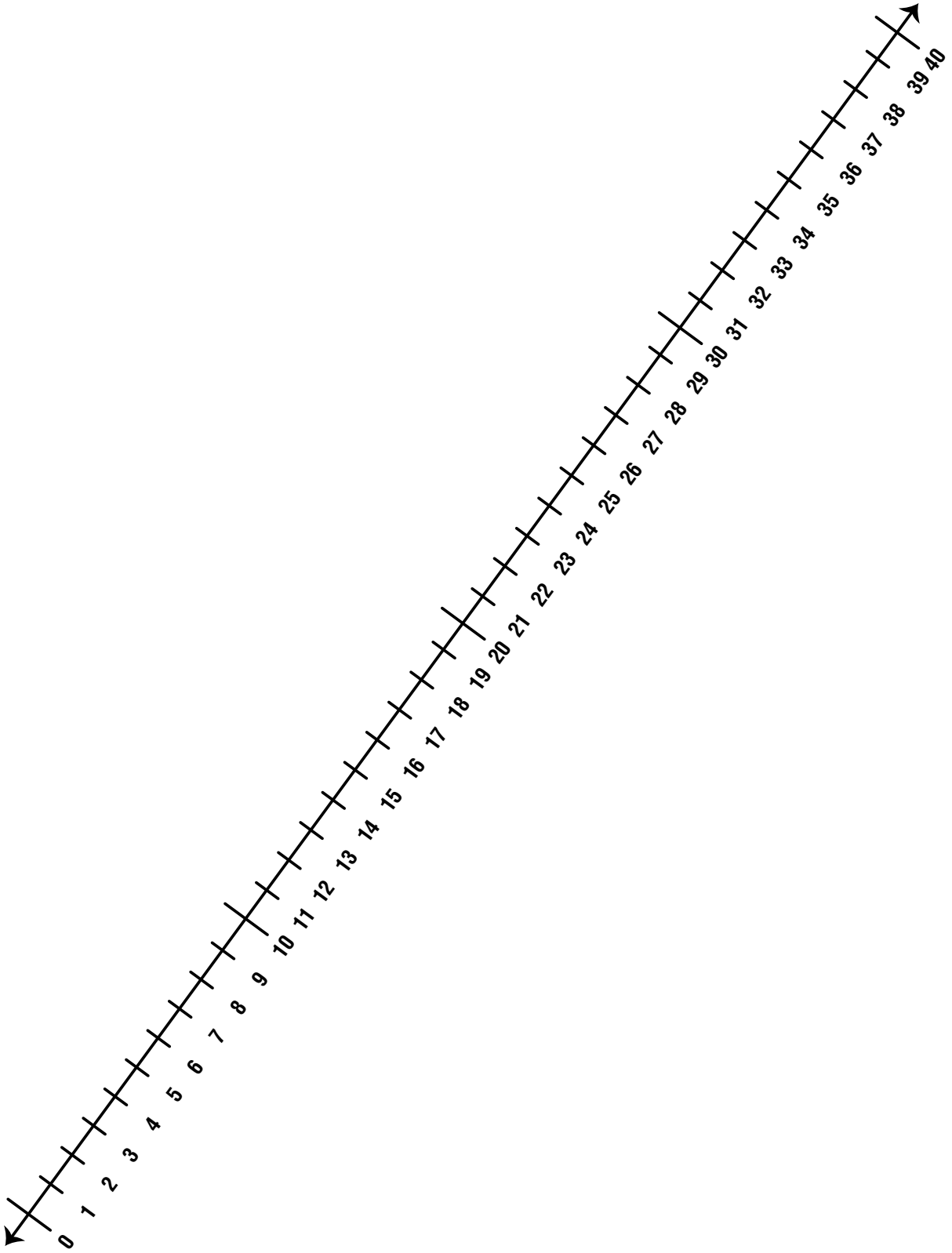

Copyright © Kendall Hunt Publishing Company