Name _____ Date _____

4. Circle all the ways to show 436.

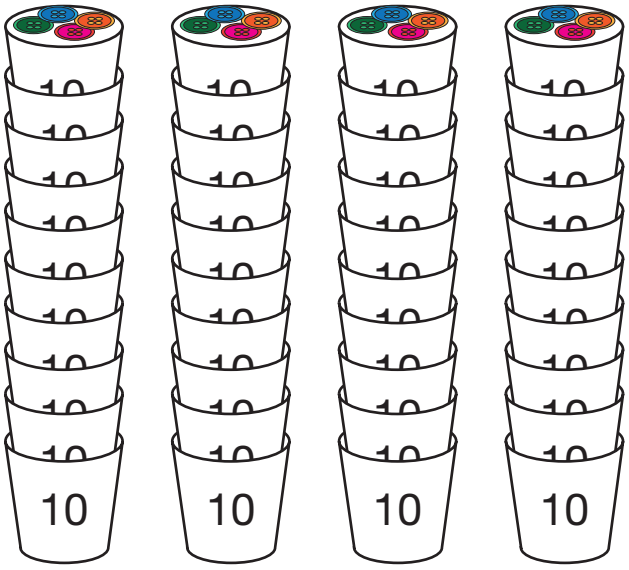

436 + 0 = 436

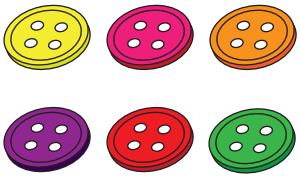

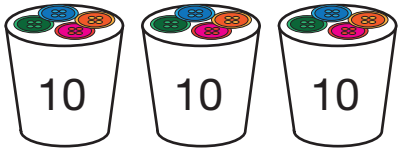

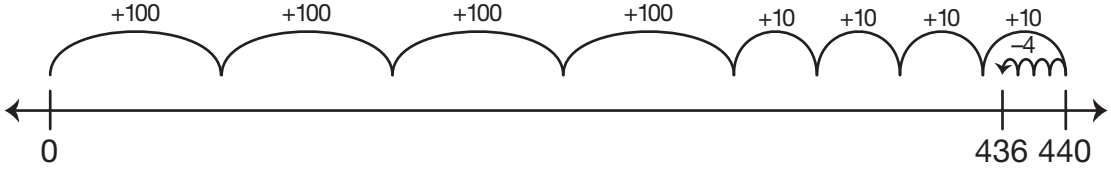

400 + 10 + 10 + 10 + 6 = 436

400 + 3 + 6 = 436

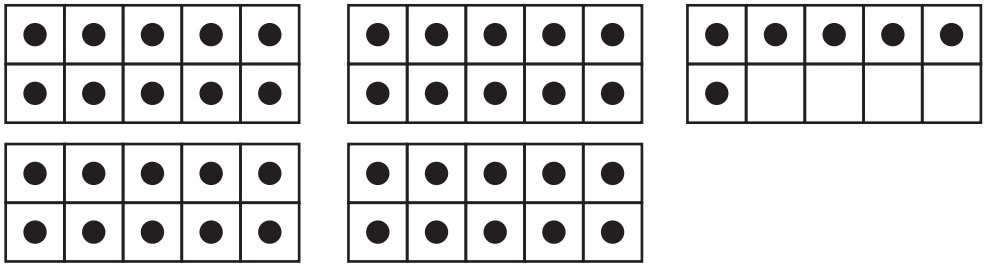

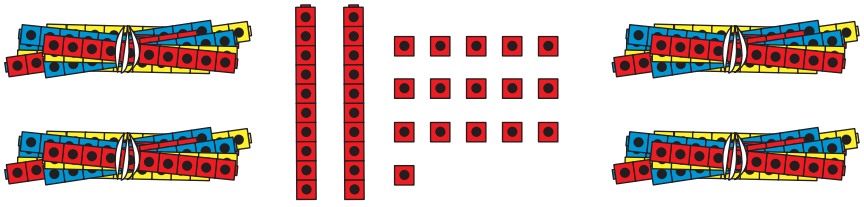

4 hundreds, 6 ones, and 3 tens

43 tens and 6 ones

Copyright © Kendall Hunt Publishing Company