Name _____ Date _____

134 and 175

1. Show 134 three different ways. Show one that uses the Fewest Pieces Rule and circle it.

Showing 134 Using Base-Ten Pieces	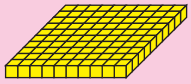 100s	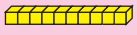 10s	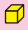 1s

2. Show 175 three different ways. Show one that uses the Fewest Pieces Rule and circle it.

Showing 175 Using Base-Ten Pieces	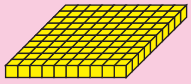 100s	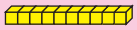 10s	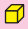 1s

Copyright © Kendall Hunt Publishing Company