Copyright © Kendall Hunt Publishing Company

Name _____ Date _____

Show Another Way

Use base-ten shorthand and a number sentence to show the number different ways.

	Number	Fewest Pieces	Another Way
1.	83	Number sentence _____	Number sentence _____
2.		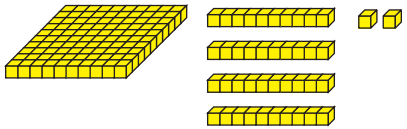 Number sentence _____	Number sentence _____
3.		Number sentence _____	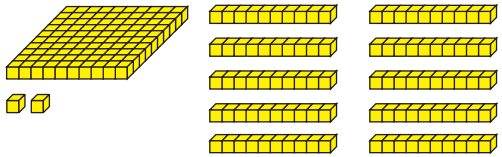 Number sentence _____