Name _____ Date _____

W Show 218

N

A. Circle the ways to show 218.

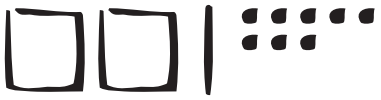

2 + 10 + 8

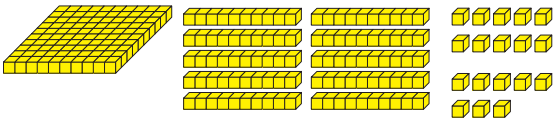

200 + 10 + 8

100 + 180 + 18

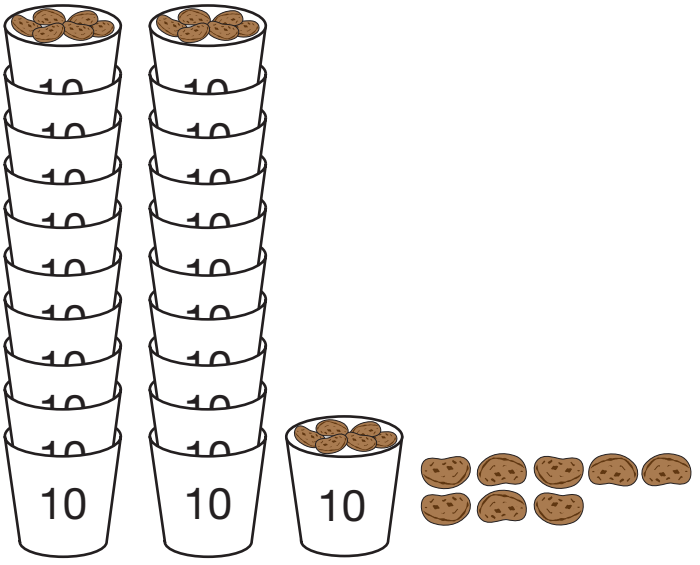

2 + 1 + 8

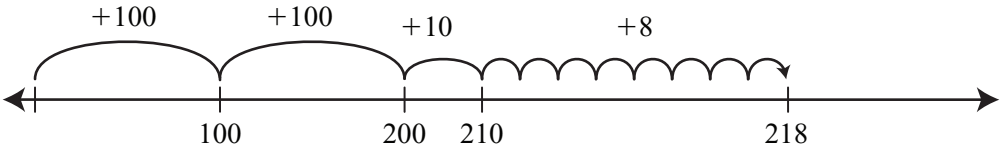

B. Show 218 another way.

Copyright © Kendall Hunt Publishing Company