Name _____ Date _____

Base-Ten Pieces and Numbers

Homework

Dear Family Member:

This page shows numbers represented by base-ten pieces. The flat piece (flat) represents 100. The long skinny piece (skinny) represents 10, and the small piece (bit) represents 1. A number may be represented in many ways. A number represented by the Fewest Pieces Rule has the fewest number of the base-ten pieces. Both pictures in the example represent 123. The second picture is circled because it uses the fewest pieces to represent the number 123.

Thank you.

Write a number sentence for each. Circle the example that uses the Fewest Pieces Rule.

Example:

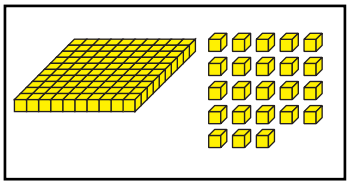

100 + 23 = 123

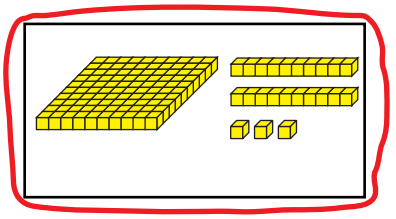

100 + 20 + 3 = 123

1.

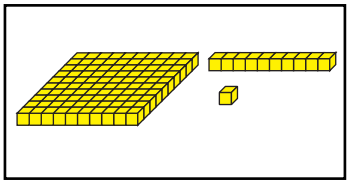

_____

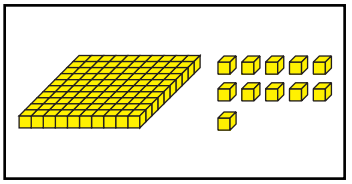

_____

Copyright © Kendall Hunt Publishing Company

Name _____ Date _____

2.

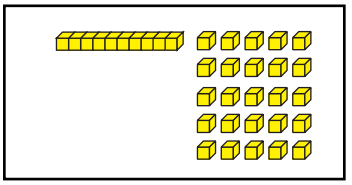

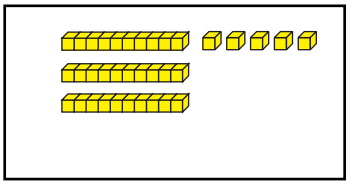

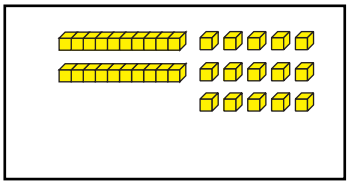

_____ _____ _____

3.

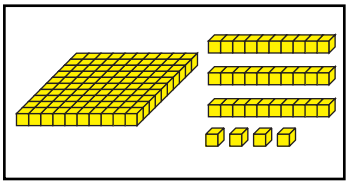

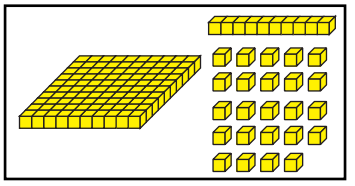

_____ _____

4.

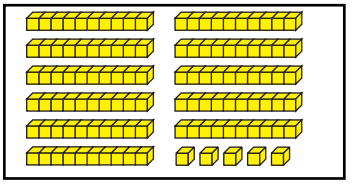

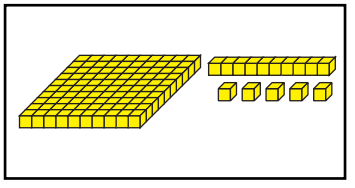

_____ _____

5.

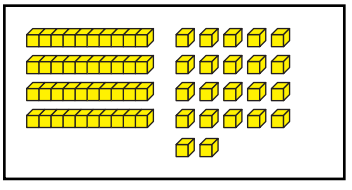

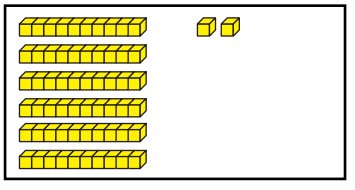

_____ _____

Copyright © Kendall Hunt Publishing Company