Name _____ Date _____

D Seashell Solving by the Seashore

Show or tell how to solve each problem.

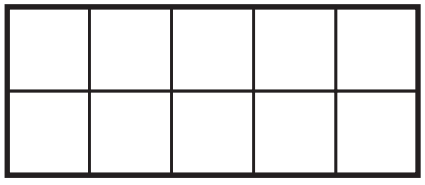

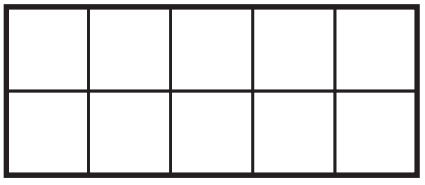

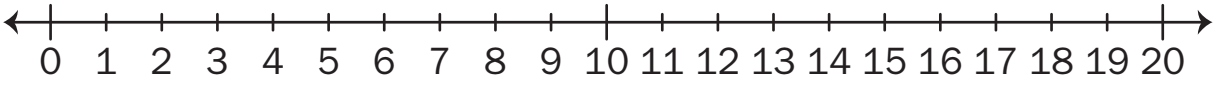

A. Sam collected seashells at the beach in the morning. In the afternoon he collected 9. At the end of the day, he had a total of 14. How many seashells did he collect in the morning?

Number sentence _____

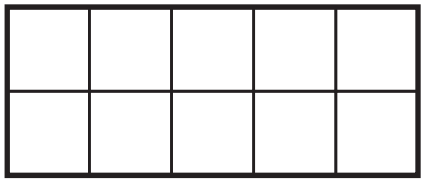

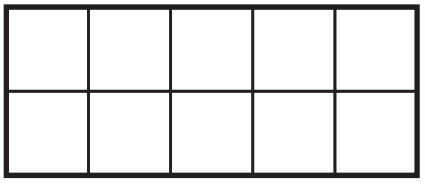

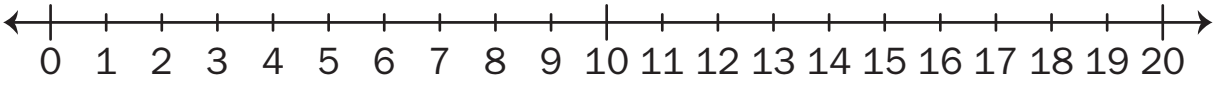

B. Maya collected 7 stones on Tuesday and 12 stones on Wednesday. How many more stones did she collect on Wednesday than on Tuesday?

Number sentence _____

Copyright © Kendall Hunt Publishing Company