




10. Mark uses these masses:




The balance looks like this.



Then Mark uses these masses.



Now the balance looks like this.



Estimate the mass of Object A. _____ grams