Name _____ Date _____

City Buildings

1. Use cubes to make buildings that look like the three pictures below. Find the volume of each building and write a number sentence to show your strategy. Include units.

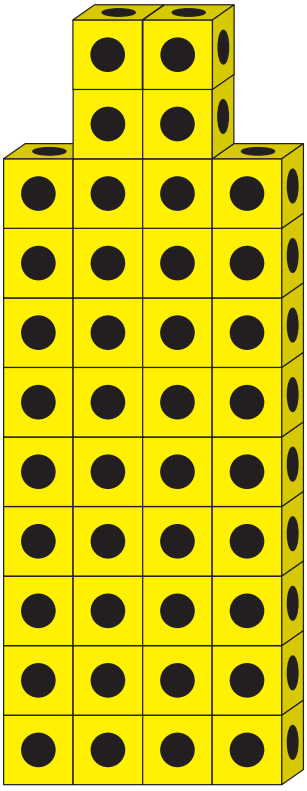

Building A

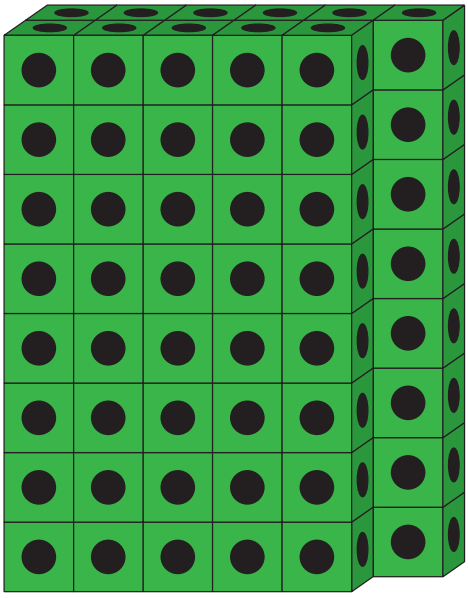

Building B

Volume _____

Number sentence _____

Volume _____

Number sentence _____

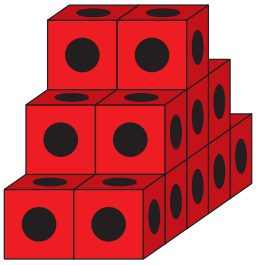

Building C

Volume _____

Number sentence _____

Copyright © Kendall Hunt Publishing Company

Name _____ Date _____

Match Up

2. Which building goes with which building plan? Draw a line from the plan to the matching building. Be ready to explain how you know.

Plan 1

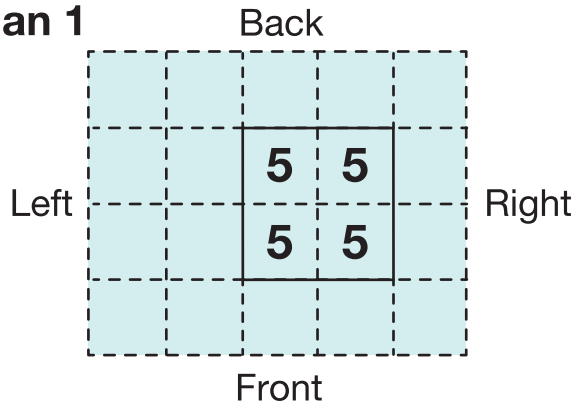

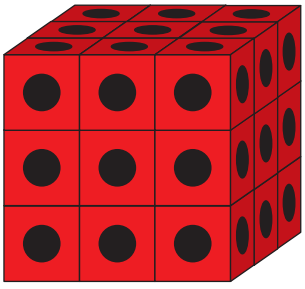

Building W

Plan 2

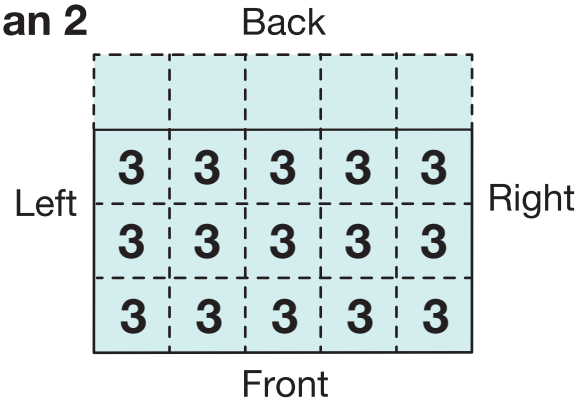

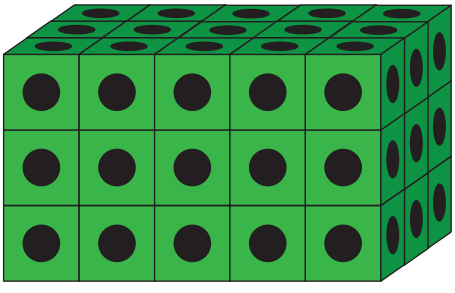

Building X

Plan 3

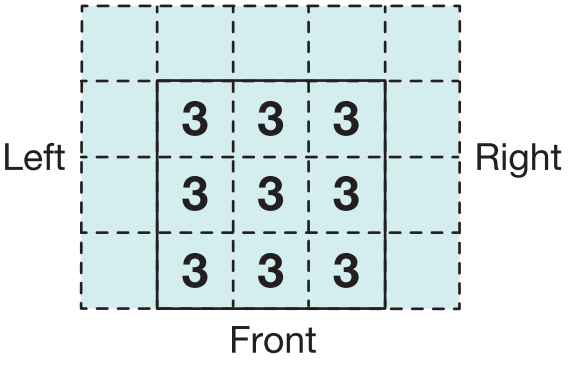

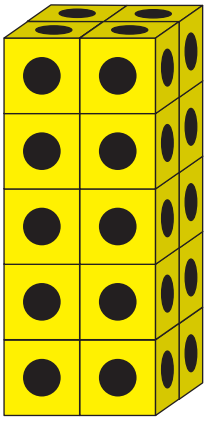

Building Y

Copyright © Kendall Hunt Publishing Company