Name _____ Date _____

3.

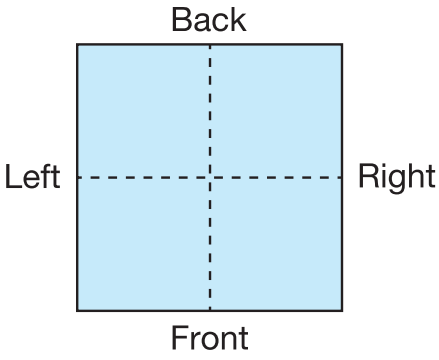

Clues:

- The floor plan is a square with each side 2 units long.
- Volume = 10 cubic units
- Height = 3 units

Number sentence _____

4.

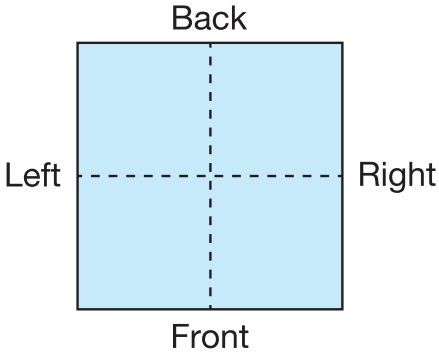

There is more than one solution to Question 3. Show another solution.

Number sentence _____

5.

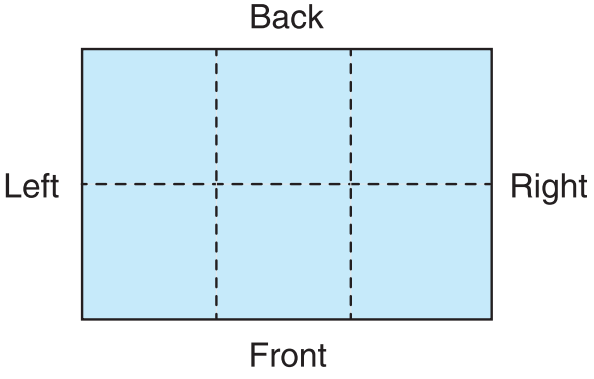

Clues:

- The floor plan is shown at the right.
- Volume = 17 cubic units
- Height = 4 units

Number sentence _____

Copyright © Kendall Hunt Publishing Company