Name _____ Date _____

Find the Twins

Homework

Look at the pictures of the buildings below. For each problem, circle the two buildings that have the same shape.

1.

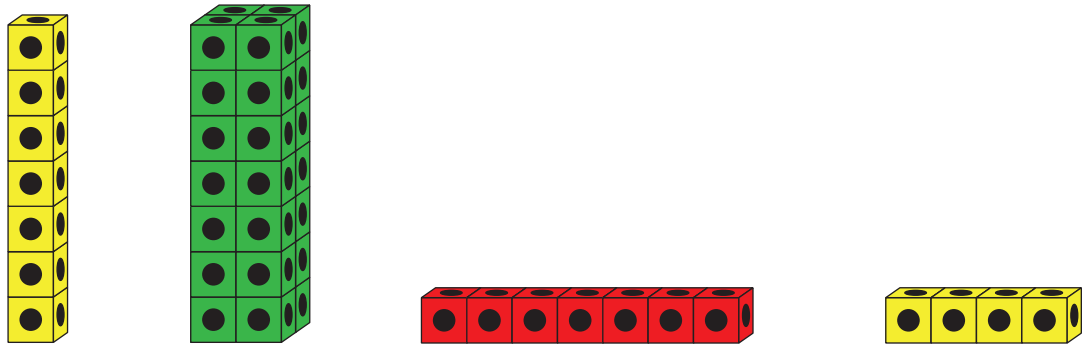

2.

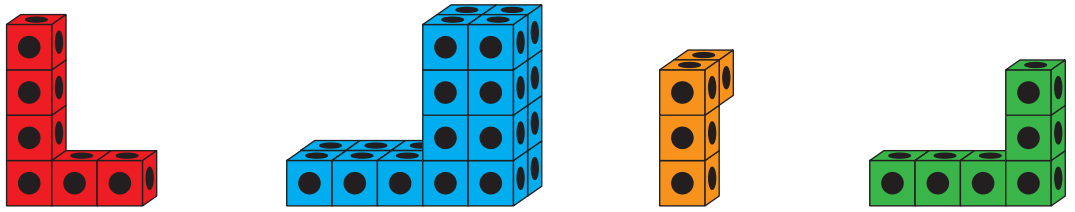

3.

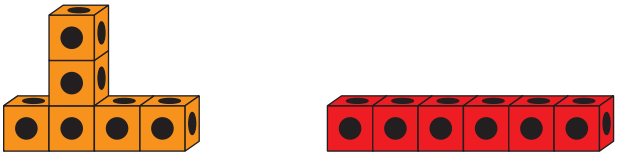

Compare the two buildings.

A. How are these two shapes alike? _____

B. How are they different? _____

Copyright © Kendall Hunt Publishing Company