Name _____ Date _____

Match Up

Homework

Match each building plan with the picture of the building and connect them with a line. Then tell what number sentence goes with each Building Plan.

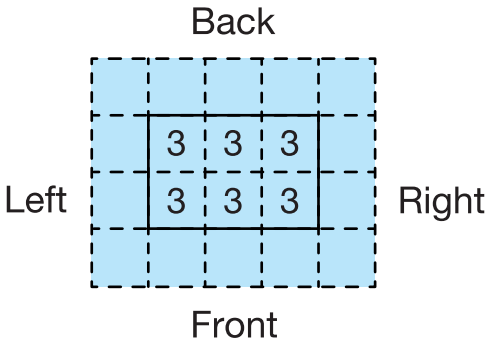

Building Plan 1

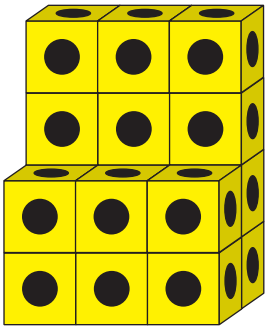

Chair Building

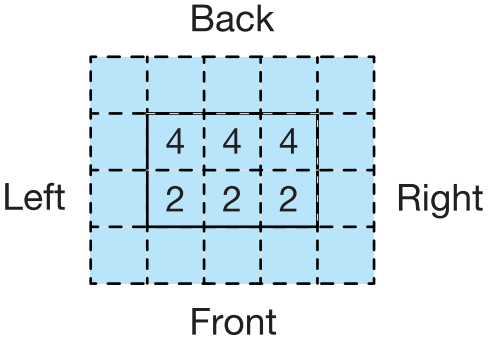

Building Plan 2

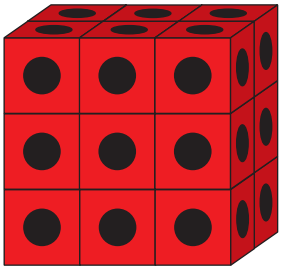

Box Building

3 + 3 + 3 + 3 + 3 + 3 = 18

Building Plan _____

2 + 2 + 2 + 4 + 4 + 4 = 18

Building Plan _____

Copyright © Kendall Hunt Publishing Company