Name _____ Date _____

Check-In: Questions 2–4

2.

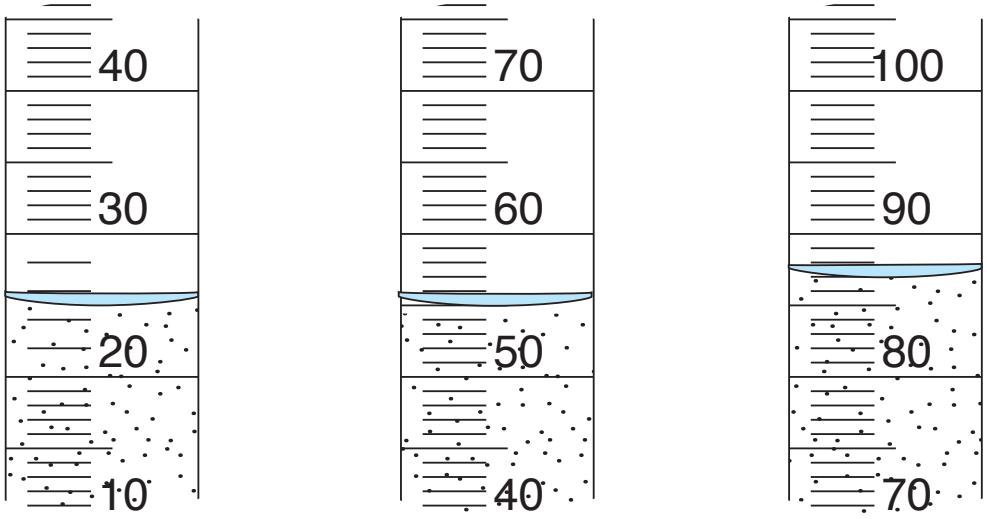

What is the volume of the water in each cylinder?

A. _____ **B.** _____ **C.** _____

Show or tell how to solve each problem.

3. Mark's cylinder was filled to 162 cc of water. Mark added 87 more cc of water. How much water is in Mark's cylinder now?

4. Tara had 241 cc of water in her cylinder. She spilled some water. Then the volume was 103 cc. How much water did she spill?

Copyright © Kendall Hunt Publishing Company