Looking at the Graduated Cylinder

Ms. Gomez and her class are working with graduated cylinders for the first time. They are talking about things they have to remember when they measure volume using the graduated cylinder.

What do you see wrong in the pictures below?

What do you see that is correct?

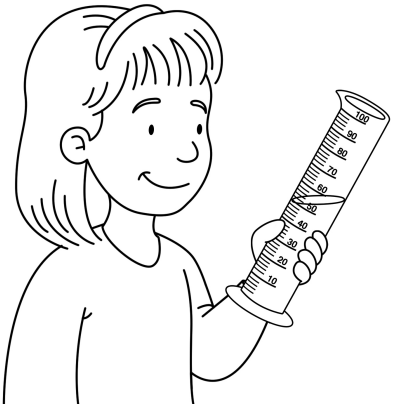

A

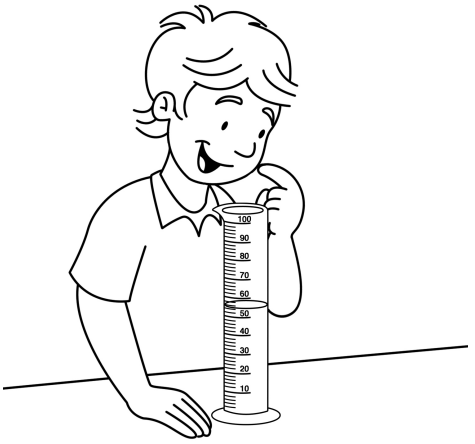

B

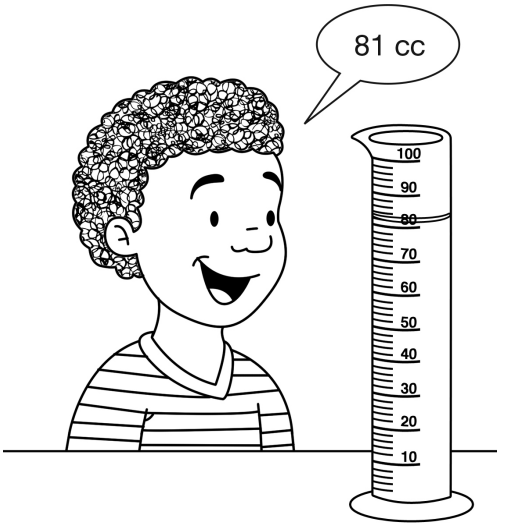

C

Copyright © Kendall Hunt Publishing Company