Name _____ Date _____

J Scales

Show the following temperatures on the scales below.

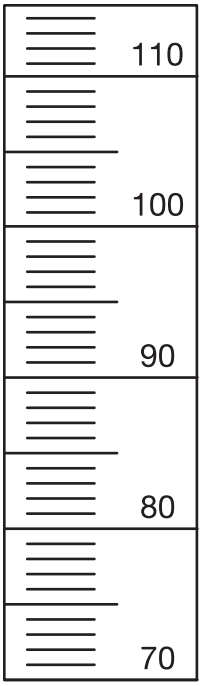

A.

83°

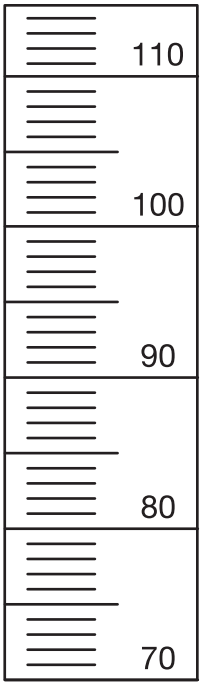

B.

96°

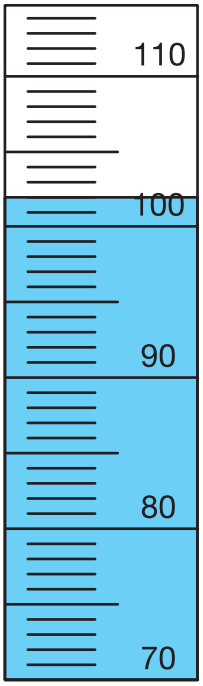

C.

_____

D. How much does the temperature on the thermometer in Question A need to increase to reach 100°? Show or tell how you know.

Copyright © Kendall Hunt Publishing Company