Name _____ Date _____

Fair Shares or Not Fair Shares

2 Fair Shares

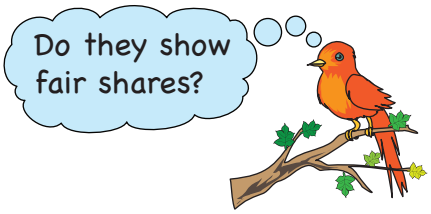

1. Circle the shapes that are cut in half.

A.

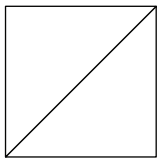

B.

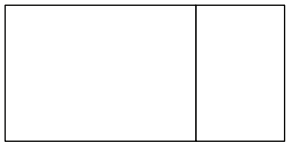

C.

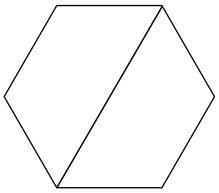

D.

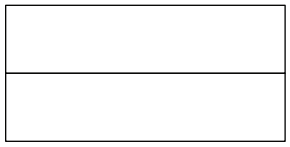

E.

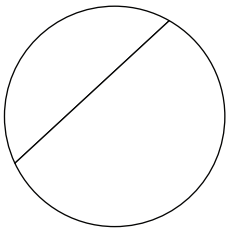

F.

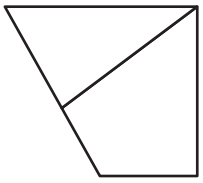

G.

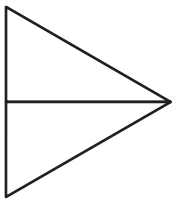

Check-In: Question 1H

H. Is the shape in Question 1B cut in half? Explain your answer.

Copyright © Kendall Hunt Publishing Company