Name _____ Date _____

Find Area on a Grid

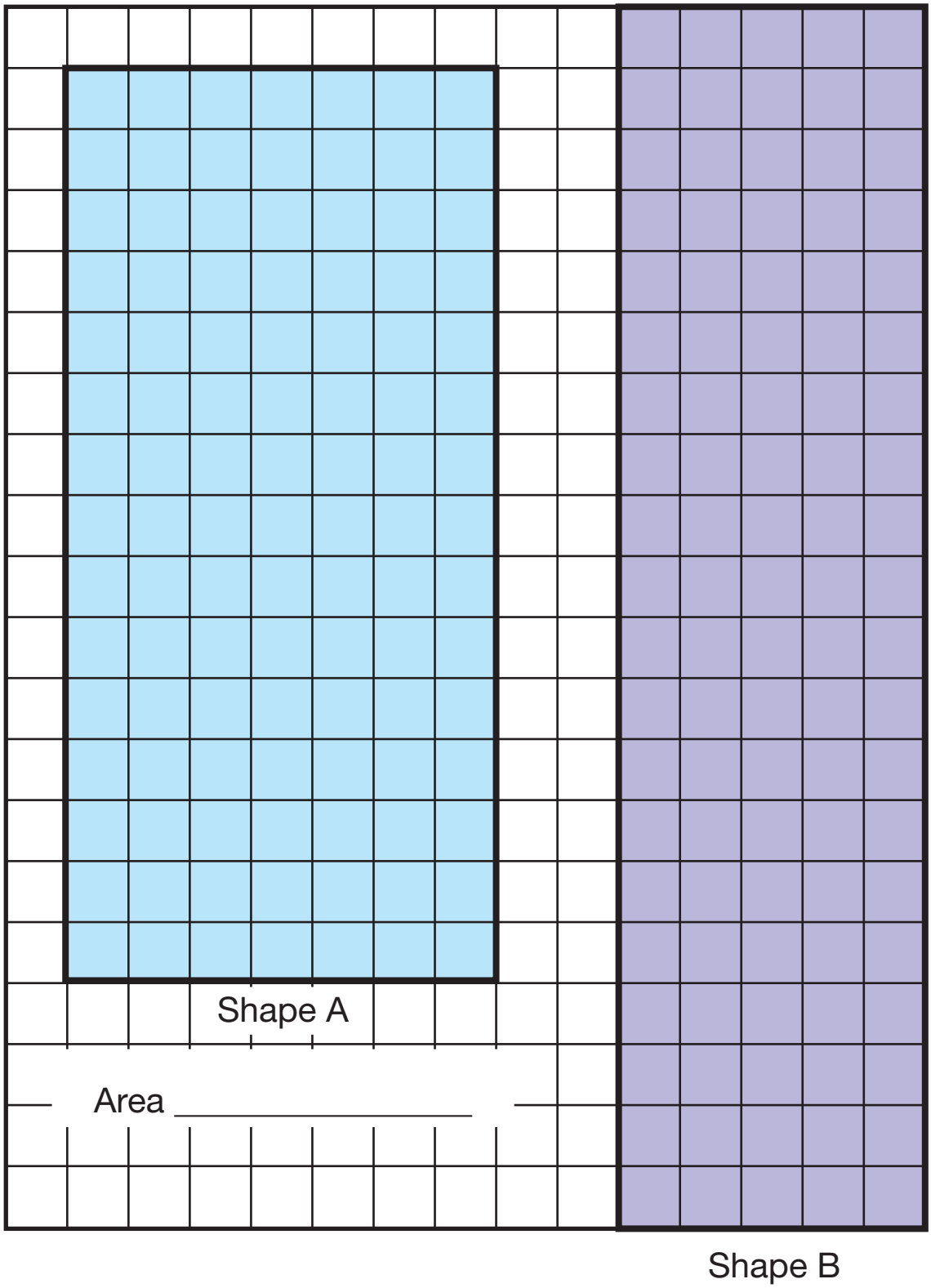

Area _____

Area _____

Copyright © Kendall Hunt Publishing Company

Name _____ Date _____

Find Area Two Ways

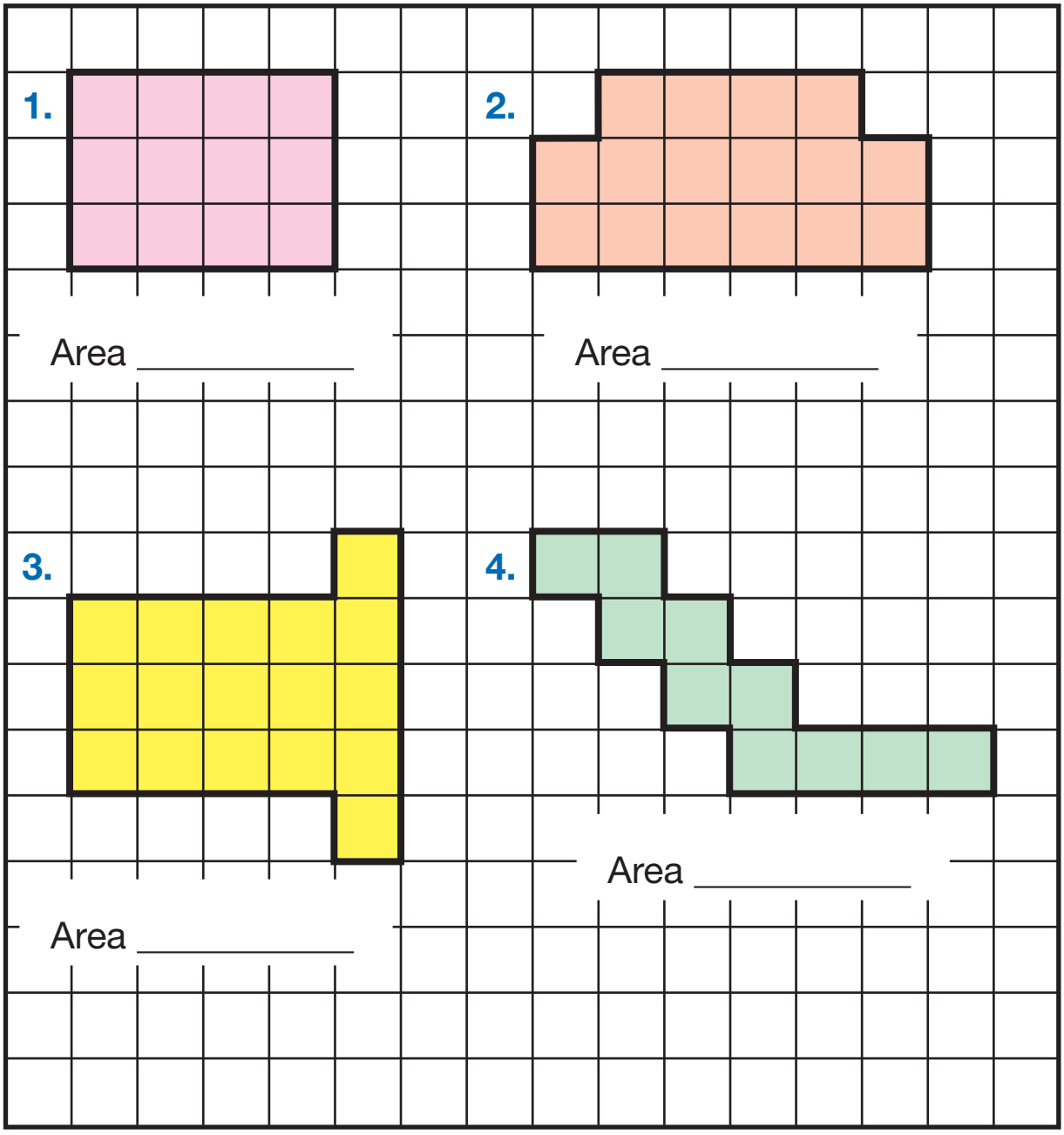

Work with your partner to find the area of the shapes two ways. Label each shape with its area. Include units.

Copyright © Kendall Hunt Publishing Company

Name _____ Date _____

Check-In: Question 5

5.

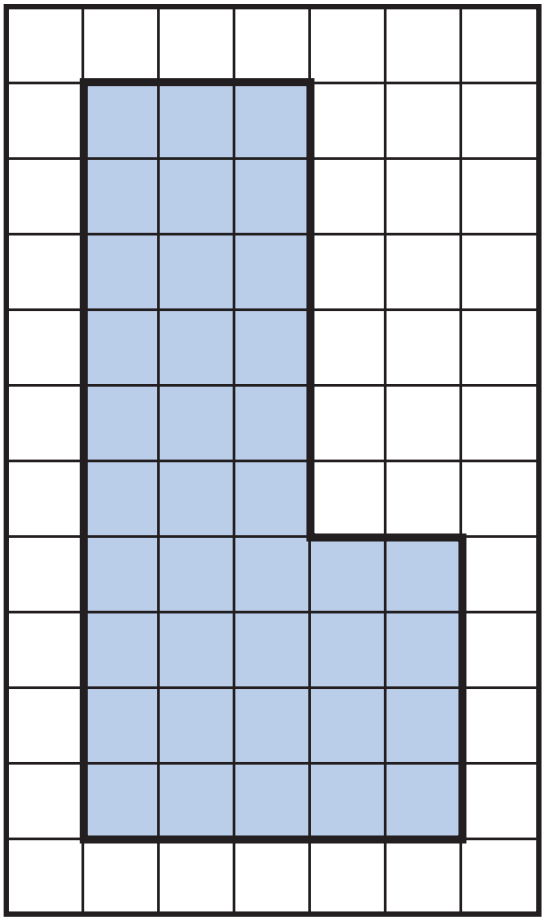

A. Find the area of this shape. Include units.

Area _____

B. Show or tell how you found the area.

Copyright © Kendall Hunt Publishing Company

Name _____ Date _____

Find Area on a Grid Check-In: Question 5 Feedback Box	Expectation	Check In	Comments
Compose and decompose shapes into smaller shapes.	E6		
Find the area of a shape on a grid using counting, repeated addition, and reasoning strategies.	E8		

	Yes . . .	Yes, but . . .	No, but . . .	No . . .
MPE5. Show my work. I show or tell how I arrived at my answer so someone else can understand my thinking.				
MPE6. Use labels. I use labels to show what numbers mean.				

Copyright © Kendall Hunt Publishing Company