Name _____ Date _____

Find Area Two Ways

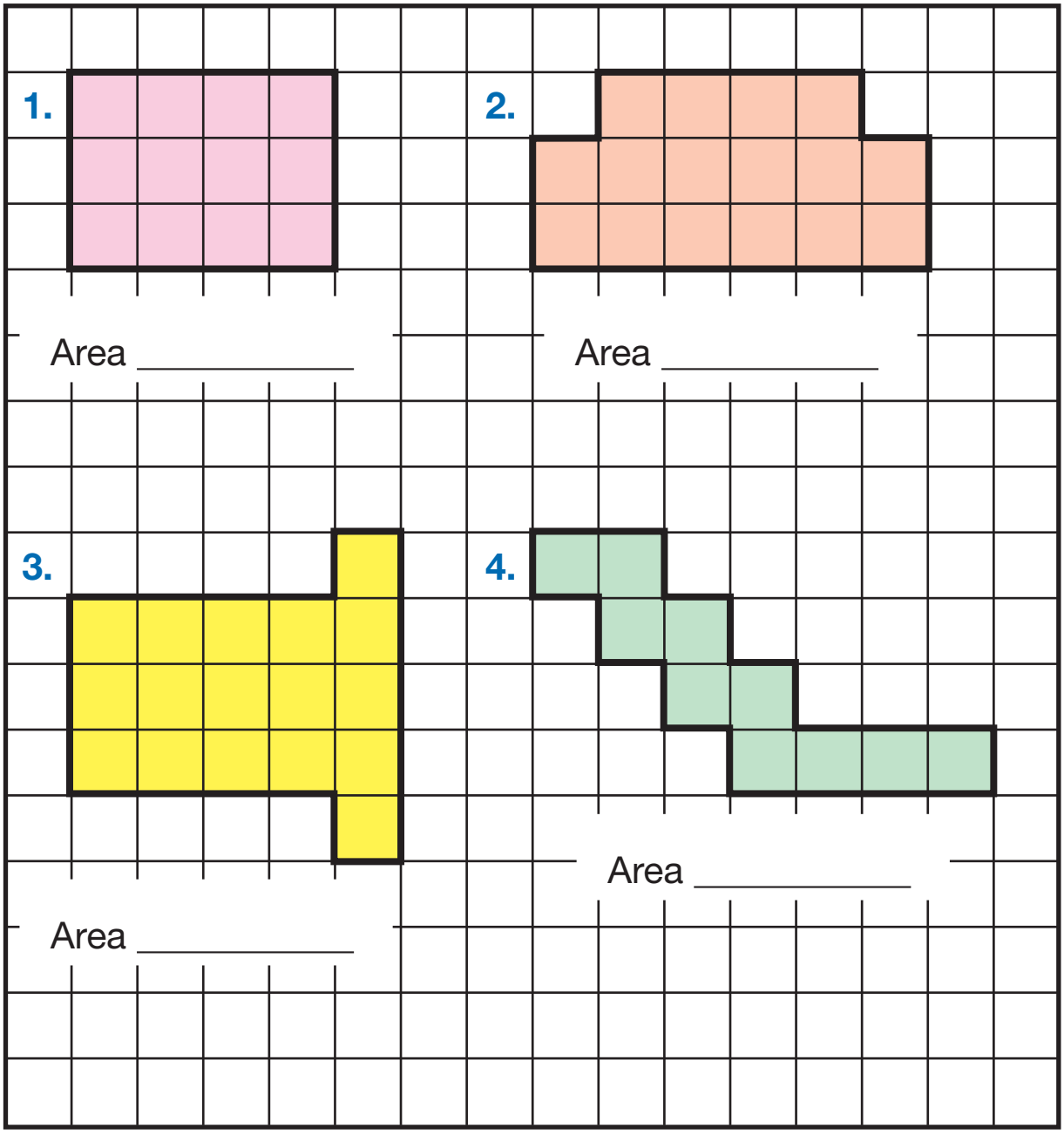

Work with your partner to find the area of the shapes two ways. Label each shape with its area. Include units.

Copyright © Kendall Hunt Publishing Company