Name _____ Date _____

Area Riddles

Count the pieces and find the total area of each shape.

1.

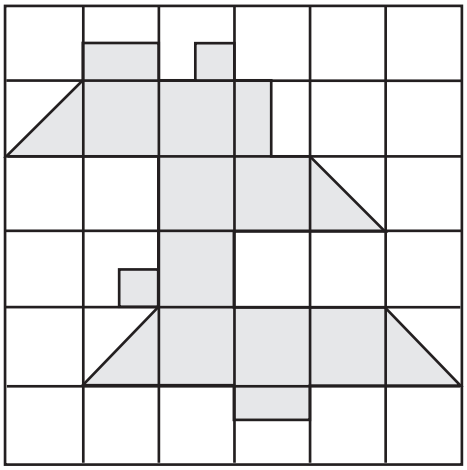

Area _____

Number of 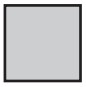 is _____.

Number of 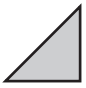 is _____.

Number of 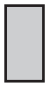 is _____.

Number of 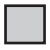 is _____.

2.

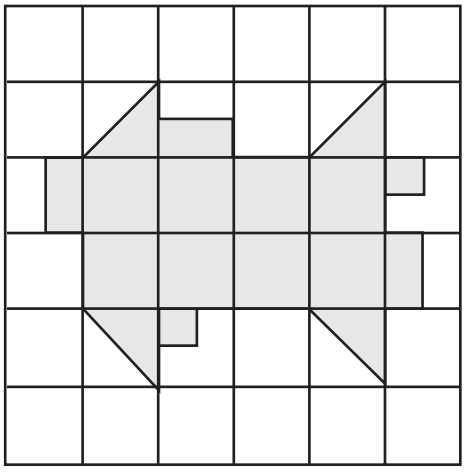

Area _____

Number of 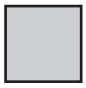 is _____.

Number of 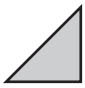 is _____.

Number of 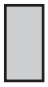 is _____.

Number of 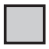 is _____.

Make another shape with the same pieces and area.

3.

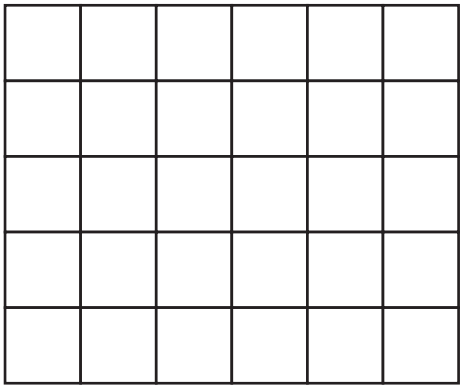

Area _____

Number of 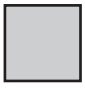 is _____.

Number of 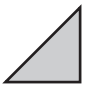 is _____.

Number of 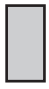 is _____.

Number of 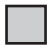 is _____.

Copyright © Kendall Hunt Publishing Company