Name _____ Date _____

For each riddle, draw a shape and find its area.

4. My number of 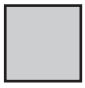 is 7.

My number of 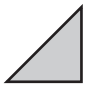 is 3.

What is my area?

_____

5. My number of 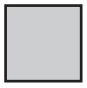 is 9.

My number of 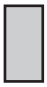 is 3.

My number of 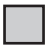 is 2.

What is my area?

_____

6. My number of 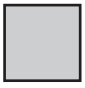 is 6.

My number of 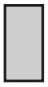 is 4.

My number of 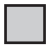 is 1.

What is my area?

_____

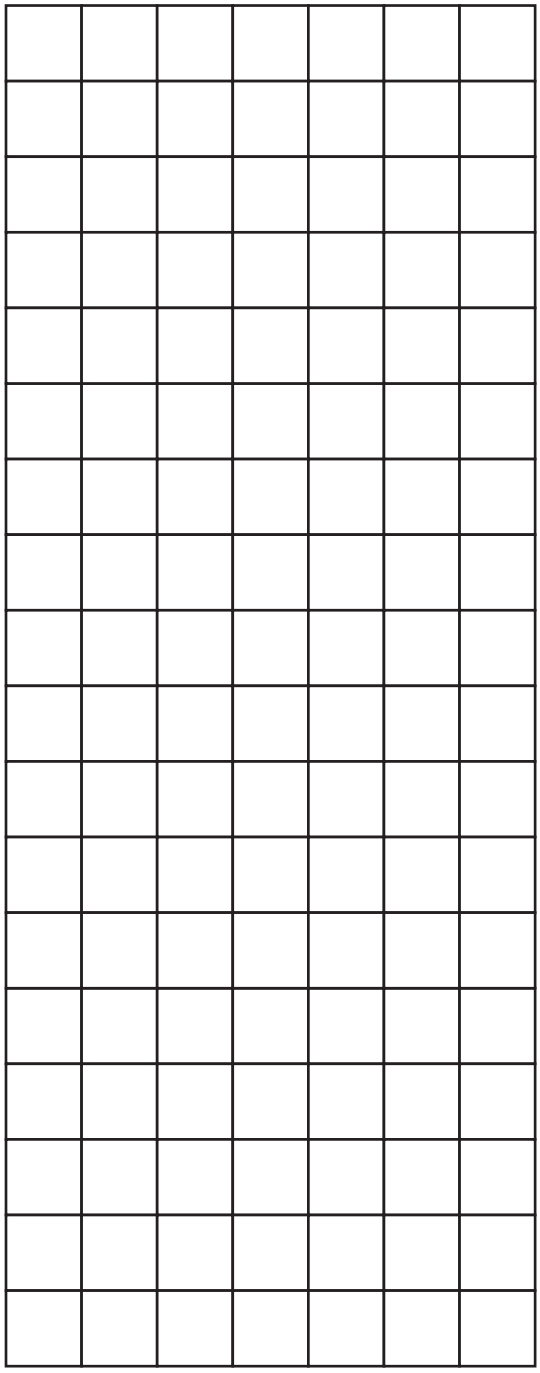

one-half	one-fourth
sq cm	

Copyright © Kendall Hunt Publishing Company