Name _____ Date _____

Shade the Shares

Homework

Color the parts described.

1.

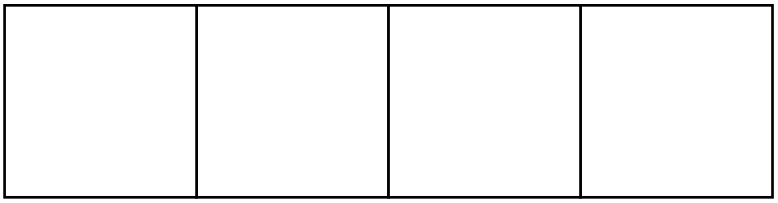

Show one of 2 equal shares by shading one-half of the rectangle.

2.

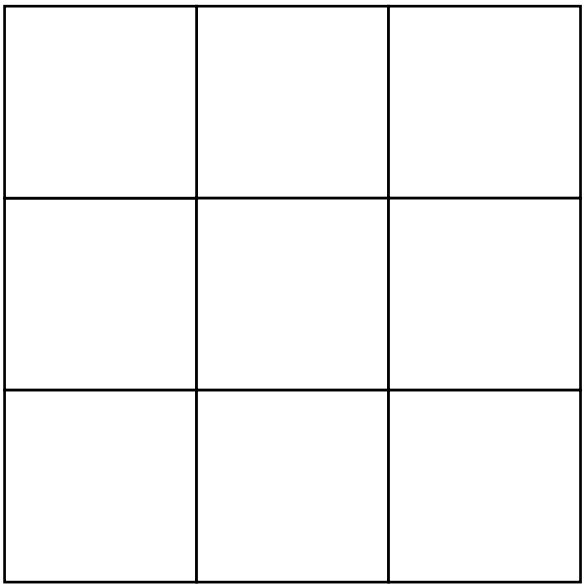

Show one of 3 equal shares by shading one-third of the rectangle.

Copyright © Kendall Hunt Publishing Company

Name _____ Date _____

3.

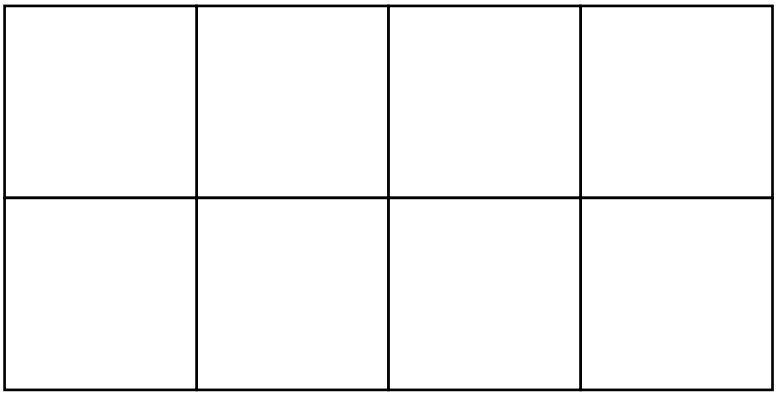

Show one of 4 equal shares by shading one-fourth of the rectangle.

4.

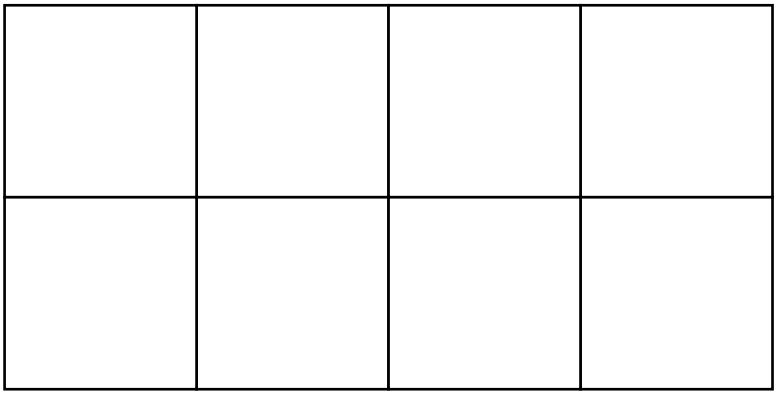

A. This is the rectangle from Question 3. Shade one-fourth of the rectangle another way.

B. Show or tell how you know you shaded one-fourth of the rectangle in Question 4A.

Copyright © Kendall Hunt Publishing Company