Name _____ Date _____

Find Area at Home

Homework

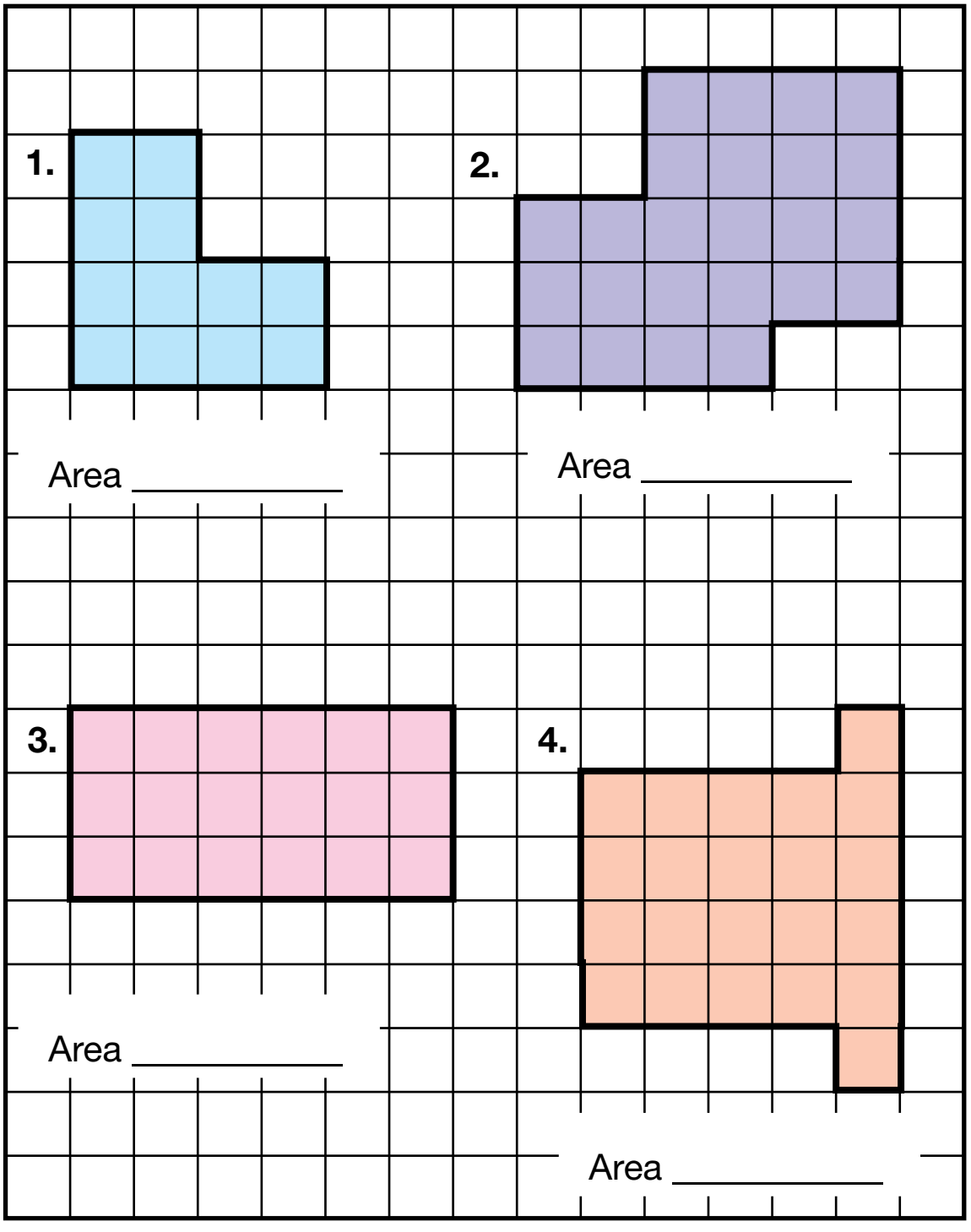

Find the area of the shapes. Label each shape with its area. Include units.

Copyright © Kendall Hunt Publishing Company

Name _____ Date _____

5.

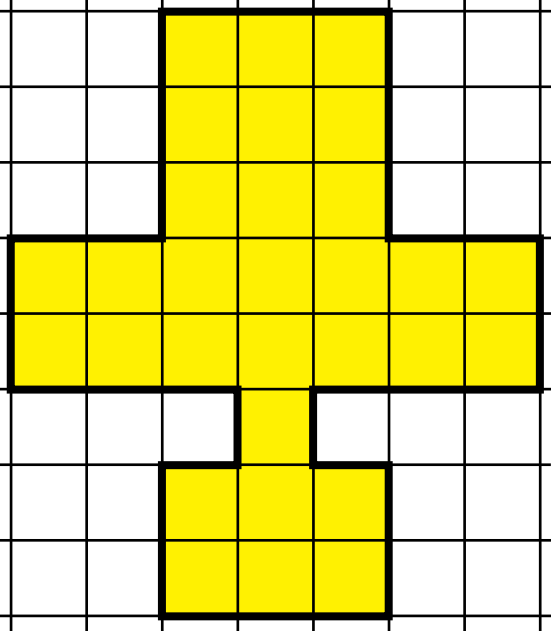

Area _____

6.

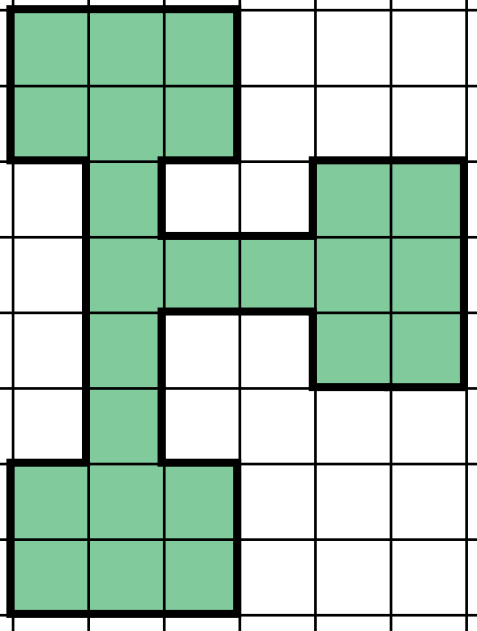

Area _____

7. Explain how you found the area of the shape in Question 6.

Copyright © Kendall Hunt Publishing Company