Name _____ Date _____

Shape Grids at Home

Homework

Find the area covered by each of the shapes shown.

1.

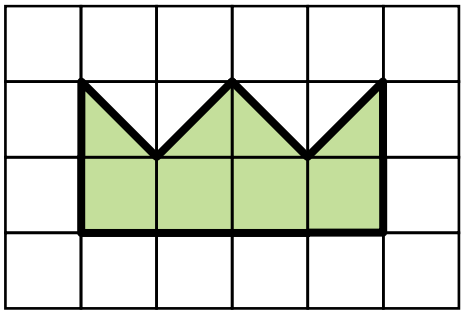

Area _____ sq cm

2.

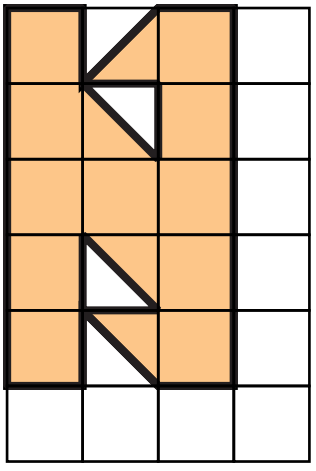

Area _____ sq cm

3.

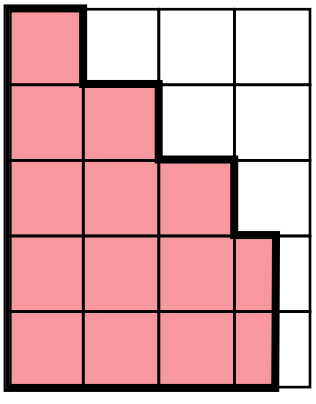

Area _____ sq cm

4.

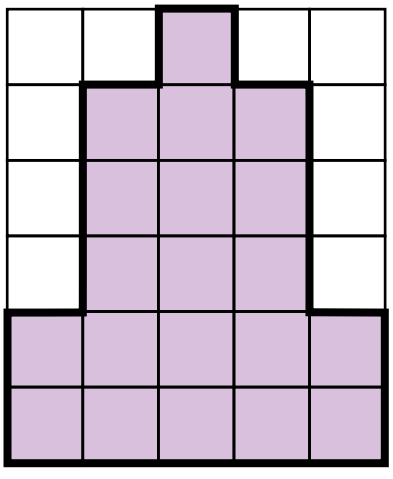

Area _____ sq cm

Copyright © Kendall Hunt Publishing Company