Name _____ Date _____

Part 3 Area of Shapes

Find the area of each shape in square centimeters.

1.

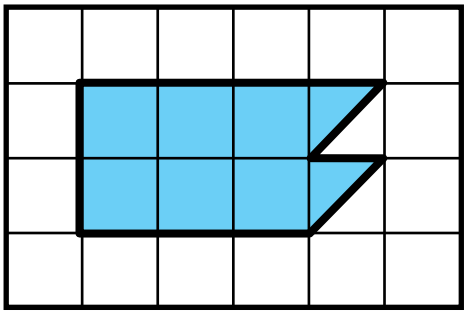

Area _____

2.

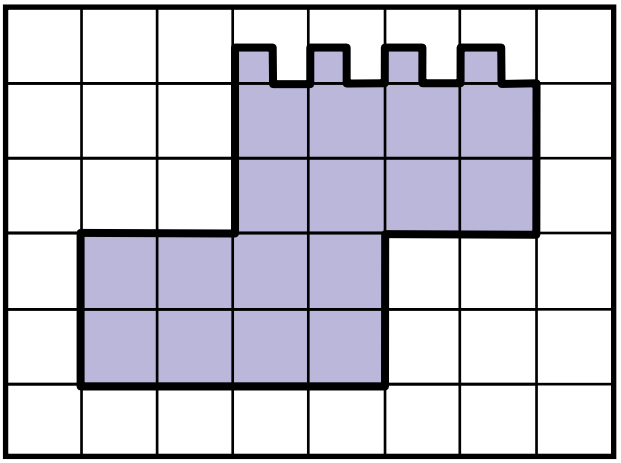

Area _____

3.

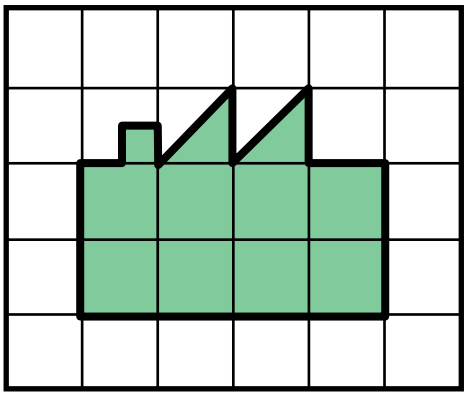

Area _____

4.

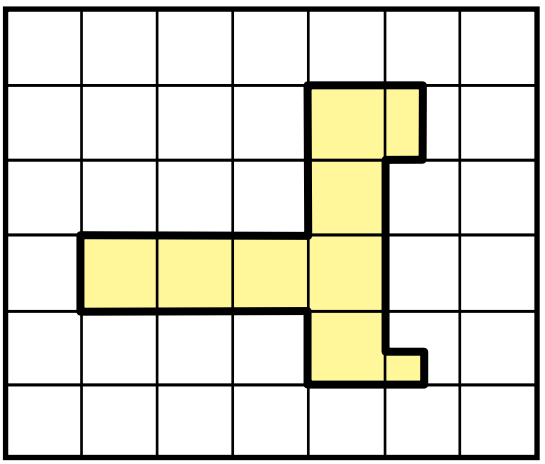

Area _____

Copyright © Kendall Hunt Publishing Company

Name _____ Date _____

Part 4 Fair Shares

1. Draw 5 dog bowls. Share 15 bones.

How many will each dog get? _____

Number sentence _____

2. Draw 3 party bags. Share 19 gumballs.

How many gumballs will be in each bag? _____

Number sentence _____

3. The pet shop owner has 17 bags of kitty treats. She needs 2 bags of kitty treats every day. How many days will the kitty treats last?

Number sentence _____

Copyright © Kendall Hunt Publishing Company