Name _____ Date _____

Part 3 Area of Shapes

Find the area of each shape in square centimeters.

1.

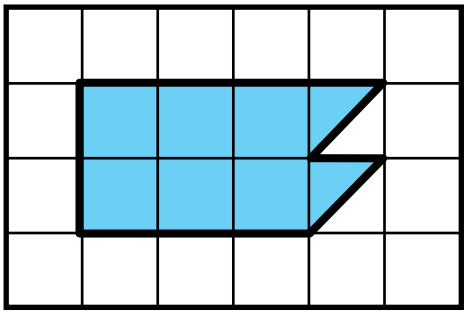

Area _____

2.

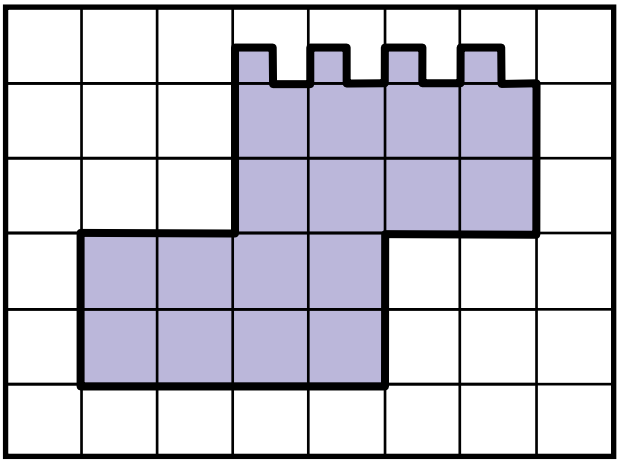

Area _____

3.

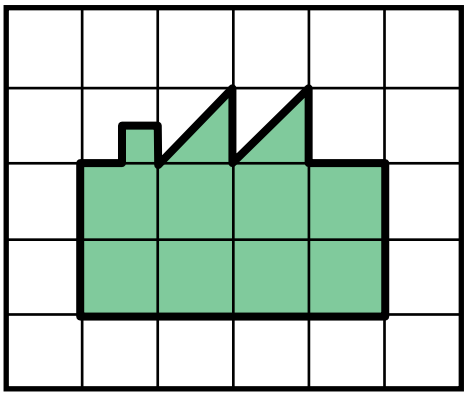

Area _____

4.

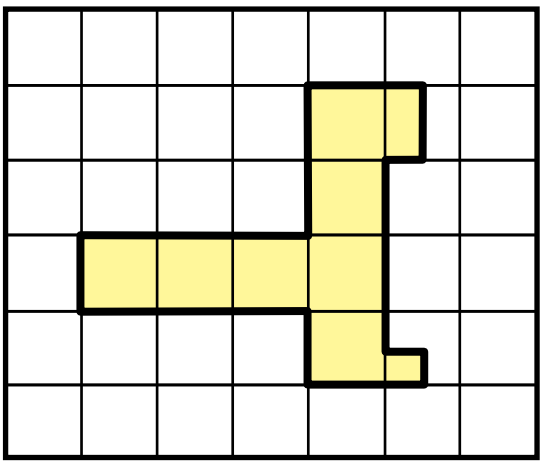

Area _____

Copyright © Kendall Hunt Publishing Company