Name _____ Date _____

Mr. Origin's Data Table

Look at Mr. Origin's map. Tell where each shape is.

Mr. Origin's Map

Shape	Distance (in cm)	Direction (Right or Left)
triangle	7	R
square		
rhombus		
hexagon		

Copyright © Kendall Hunt Publishing Company