Name _____ Date _____

1. Use the map to fill in data to tell where each shape is.

Where Are They

Shape	Distance (in cm)	Direction (Right or Left)
square		
rhombus		
triangle		
hexagon		

Copyright © Kendall Hunt Publishing Company