Name _____ Date _____

What Is the Difference?

Homework

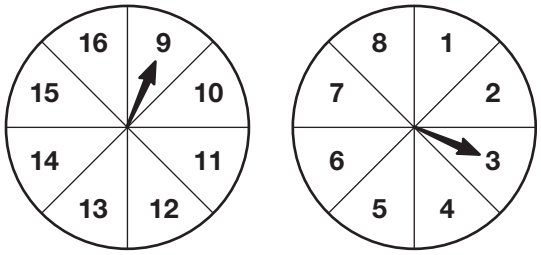

Carla and Nisha used two different spinners to make subtraction number sentences. Write a subtraction number sentence for each of their spins.

1. _____

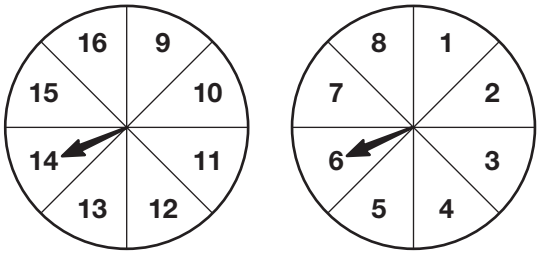

2. _____

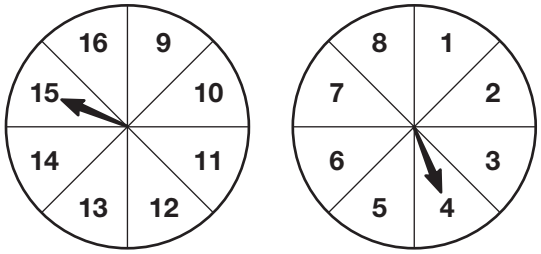

3. _____

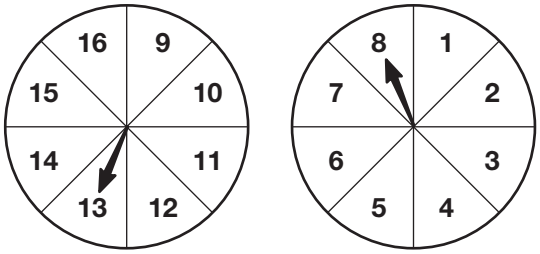

4. _____

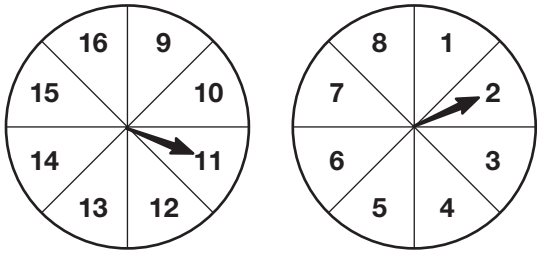

5. _____

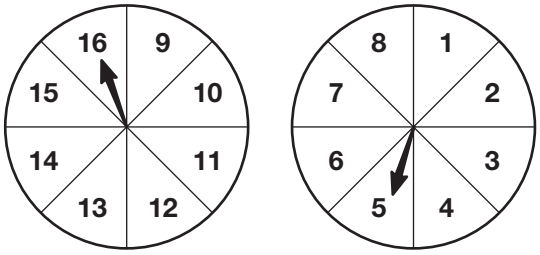

6. _____

7. Look at the numbers on the spinners in Question 6. Will you ever be able to spin a number sentence that will have a difference of zero? Show or tell how you know.

Copyright © Kendall Hunt Publishing Company