Name _____ Date _____

Broken Clocks

The minute hand is missing from these clocks. Decide the hour and then estimate the number of minutes past the hour. Use your individual clock to help you.

1.

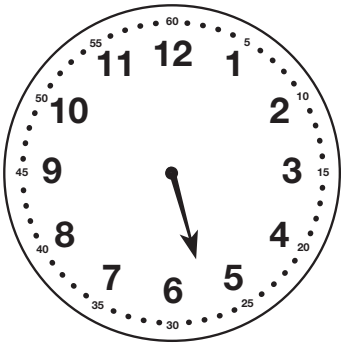

_____

2.

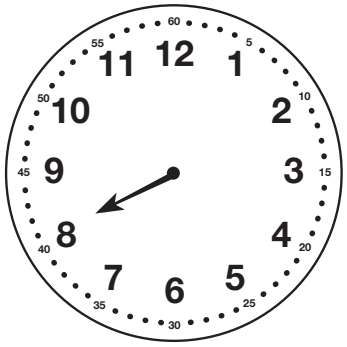

_____

3.

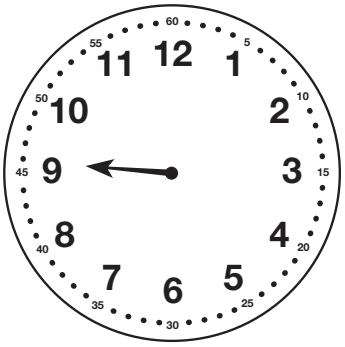

_____

4.

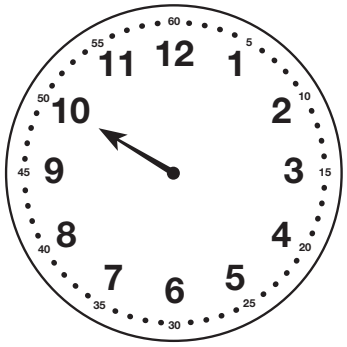

_____

5.

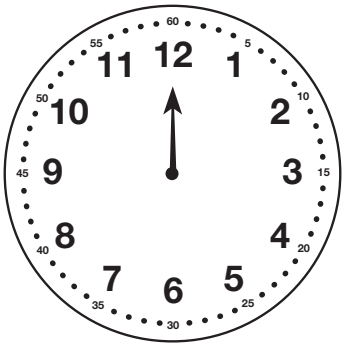

_____

6.

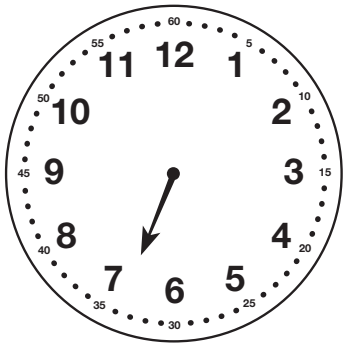

_____

Copyright © Kendall Hunt Publishing Company

Name _____ Date _____

Check-In: Questions 7–12

7.

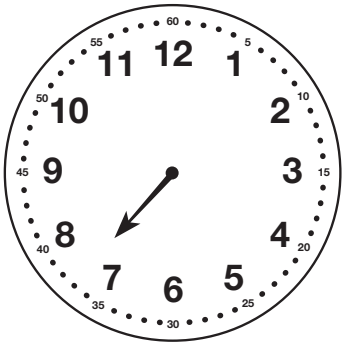

_____

8.

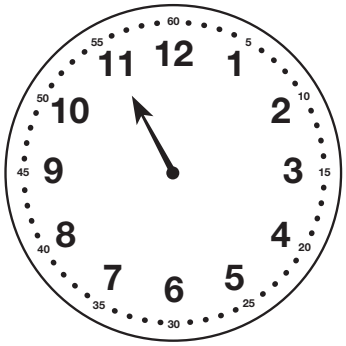

_____

9. Tell how you decided the time shown on the clock in Question 7.

10.

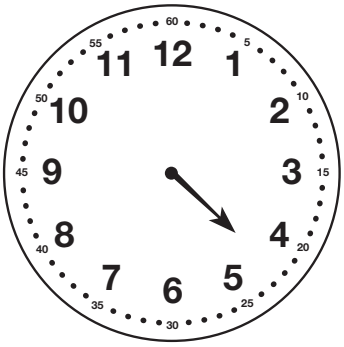

_____

11.

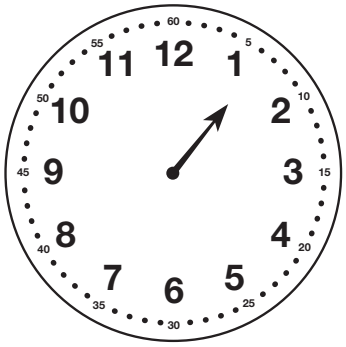

_____

12. Tell how you decided the time shown on the clock in Question 11.

Copyright © Kendall Hunt Publishing Company