Name _____ Date _____

Show the start time, stop time and the elapsed times for each of the following situations.

4. Irma and Nila started practicing their song for the school concert at 3:30. They finished practicing at 5:00.

Start Time

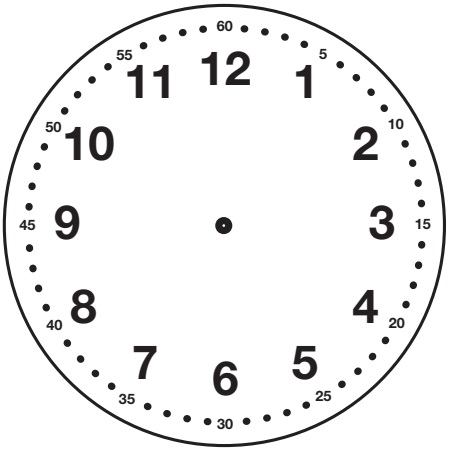

Stop Time

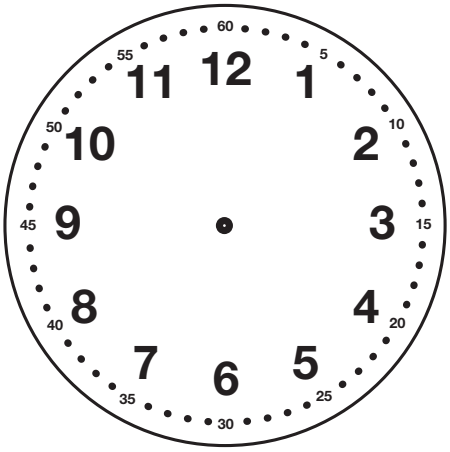

Elapsed time _____

5. Keenya and John started decorating cookies at 9:00. They decorated the last cookie at 10:45.

Start Time

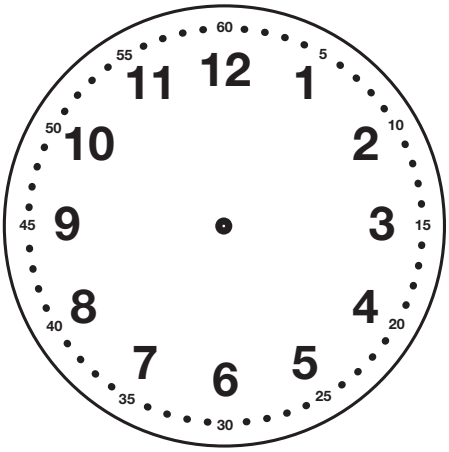

Stop Time

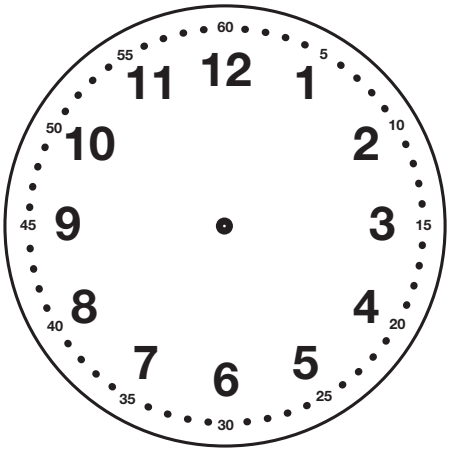

Elapsed time _____

Copyright © Kendall Hunt Publishing Company