Name _____ Date _____

Part 4 Finding Area

1.

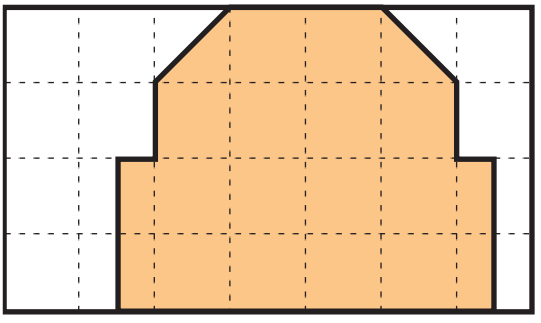

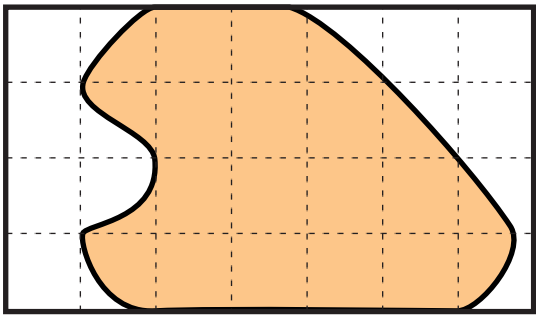

Predict which shape has the greater area, Shape A or Shape B. Circle your choice and find the area of each shape.

Shape A

_____

Shape B

_____

2.

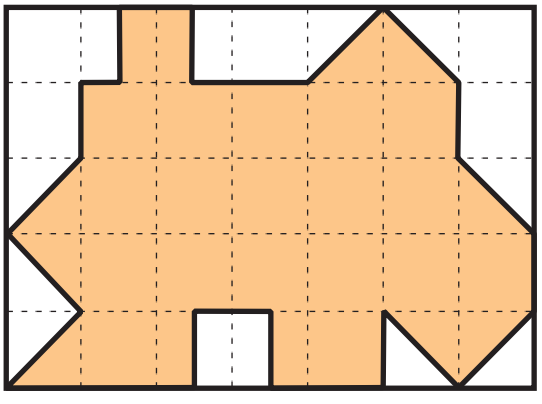

A. Find the area of Shape C.

Shape C

_____

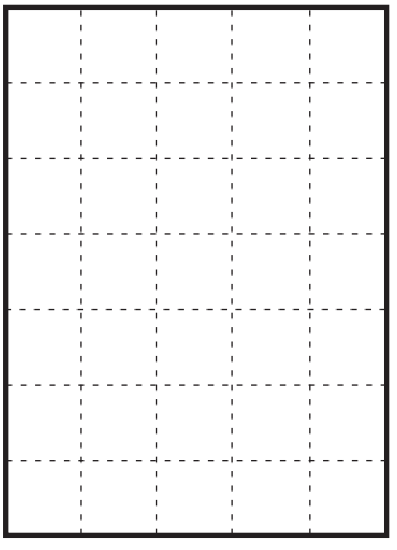

B. Draw a different shape with the same area as Shape C.

Copyright © Kendall Hunt Publishing Company