Name _____ Date _____

Time to the Nearest Minute

Write the time shown on each clock. Give the time to the nearest minute. Use your individual clocks to help you.

1.

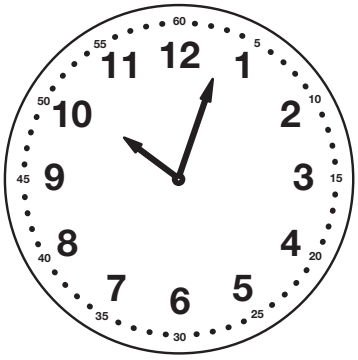

_____

2.

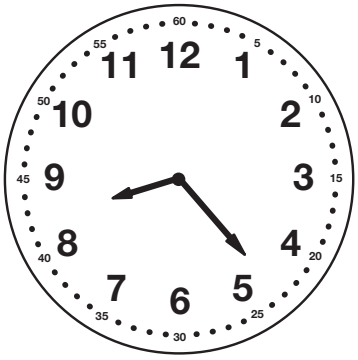

_____

3.

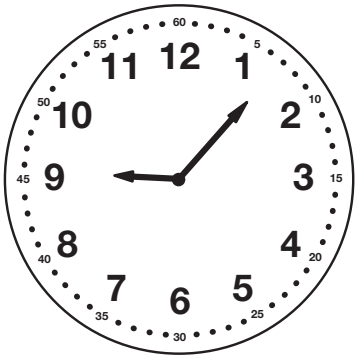

_____

4.

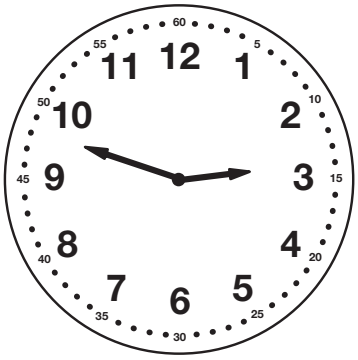

_____

5.

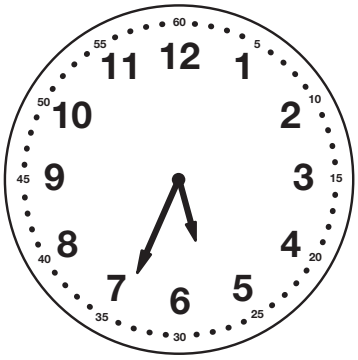

_____

6.

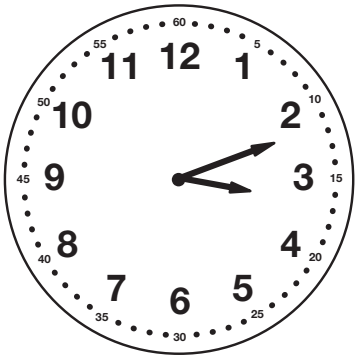

_____

Copyright © Kendall Hunt Publishing Company