Name _____ Date _____

Fractions in Shapes

1. A. Shade each picture to show $\frac{3}{4}$ of each whole:

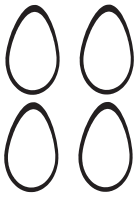

Eggs

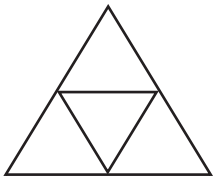

Design

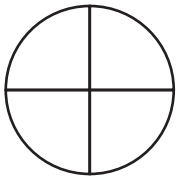

Cake

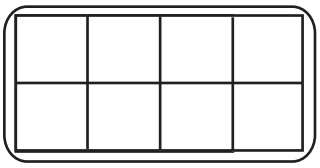

Pan of Lasagna

B. Draw another picture to show $\frac{3}{4}$.

2. The large square is one whole. Show each whole divided into parts.

A. halves

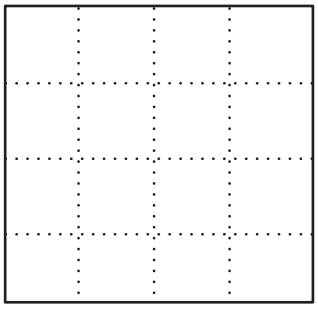

B. fourths

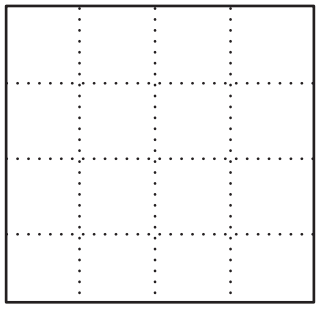

C. eighths

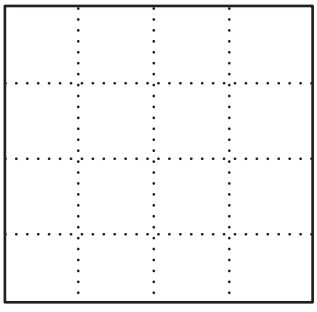

Copyright © Kendall Hunt Publishing Company