Name _____ Date _____

5. If this is the unit whole, write a number for the shaded part below.

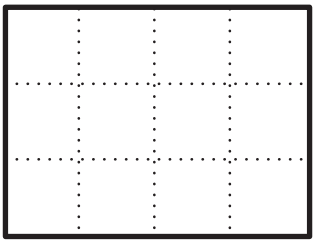

Unit Whole

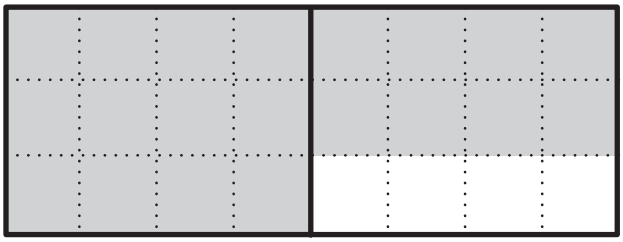

_____

6. If 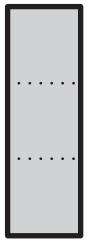 is $\frac{1}{5}$, show the unit whole.

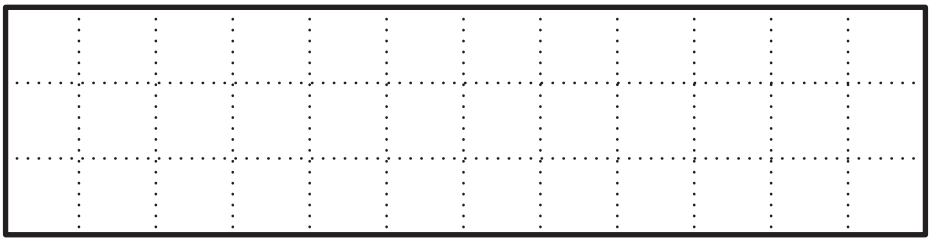

7. If 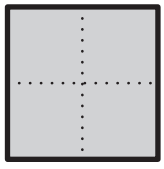 is $\frac{1}{8}$, show the unit whole.

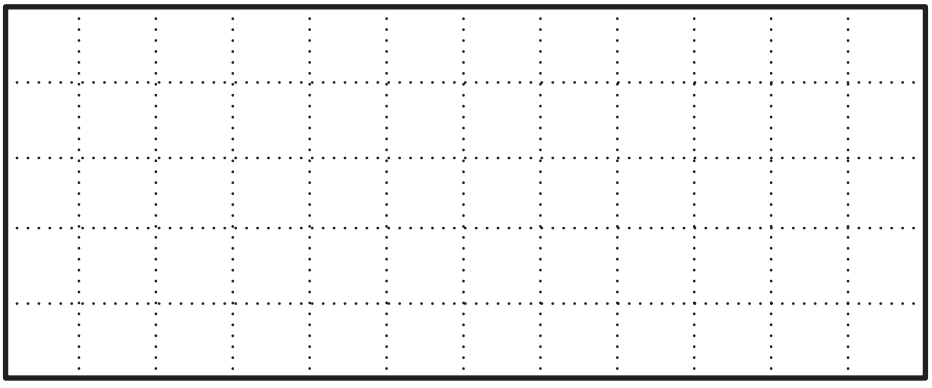

Copyright © Kendall Hunt Publishing Company