Name _____ Date _____

Perimeter Page

Imagine a bug crawling on the outside path of the shape. The distance it walks is called the **perimeter**. Find the perimeter of each shape. Measure to the nearest whole centimeter.

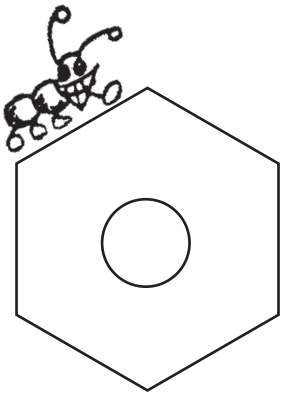

Perimeter _____

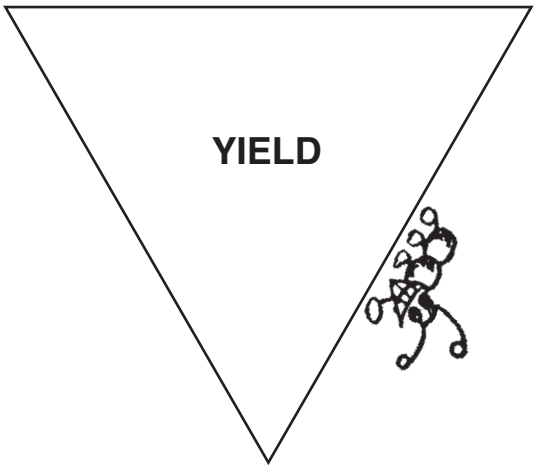

Perimeter _____

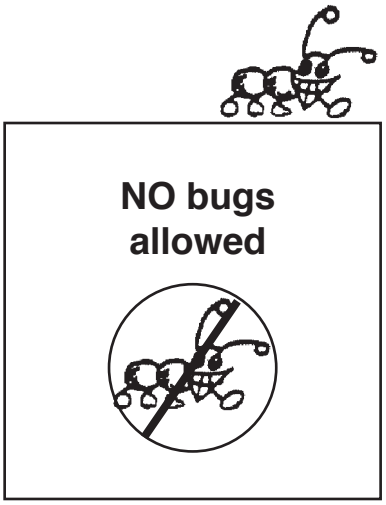

Perimeter _____

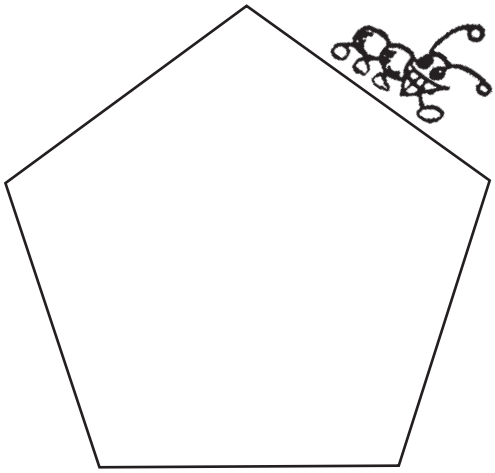

Perimeter _____

Copyright © Kendall Hunt Publishing Company