Copyright © Kendall Hunt Publishing Company

Name _____ Date _____

Edges, Vertices, and Faces Table

Look at each skeleton of a 3-D shape that you made. Complete the table to describe each shape.

	Type of Shape	Number of Edges	Number of Vertices	Number of Right Angles (square corners)	Number of Faces (surfaces)	Sets of Parallel Faces	Describe Congruent Faces
1.	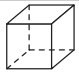						
2.	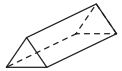						
3.	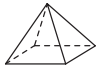						
4.	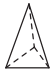						
5.	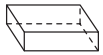						
6.	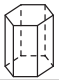						
7.	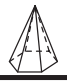						
8.	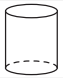						
9.	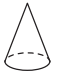						