Name _____ Date _____

Tangram Sort

1. Sort all 7 tangram pieces. Trace the tans to record the groupings. Circle each separate group.

2. Describe how you decided to sort your pieces.

Copyright © Kendall Hunt Publishing Company

Student Activity Book - Page 419

Student Activity Book

Tangram Sort (SAB p. 419)
Questions 1–2*

See Lesson Guide Part 1 for possible sorts.

Area of Tans (SAB pp. 421–422)
Questions 1–2*

See Figure 5 in the lesson for the areas of the tans. See Figure 6 in the lessonfor possible answers to Question 2.

Name _____ Date _____

Area of Tans

1.

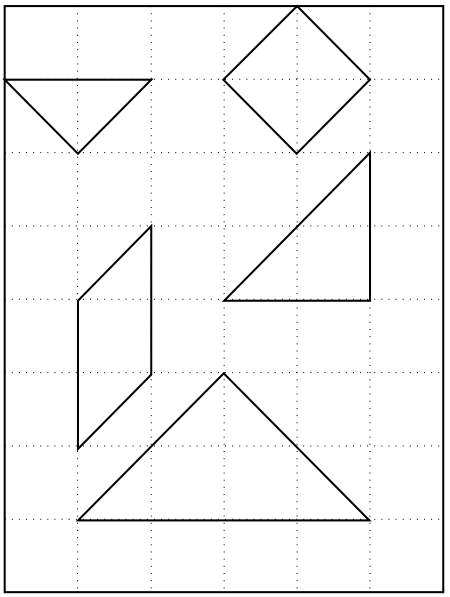

Write the area of each tan on the shape.

Copyright © Kendall Hunt Publishing Company

Student Activity Book - Page 421

Name _____ Date _____

Larger Triangles

2.

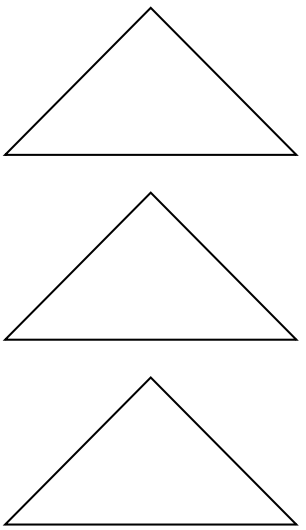

Cover the large triangle with tans. Trace each shape and label it with the area.

DRAFT Copyright © 2012 • TIMS Project, Inc. • DO NOT DISTRIBUTE

Student Activity Book - Page 422

*Answers and/or discussion are included in the lesson.

Copyright © Kendall Hunt Publishing Company

Student Activity Book

Make and Measure (SAB p. 423)
Homework
Questions 1–2

1.

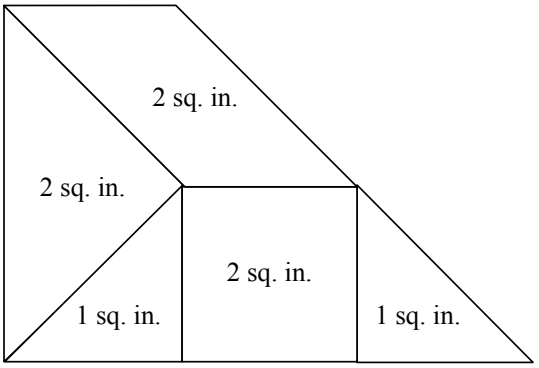

Students' shapes and their areas will vary. Sample shape:

2.

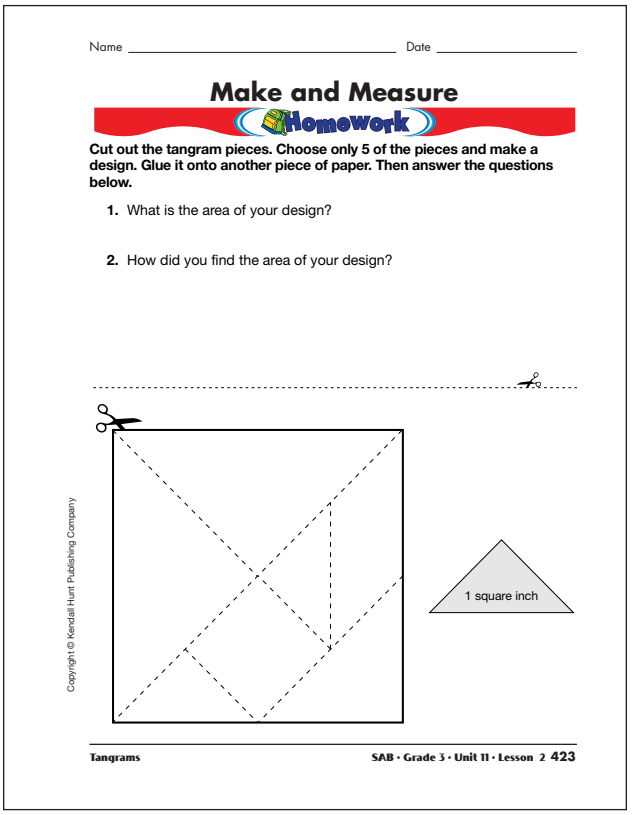

Students can use the area of the small triangle or the Area of Tangram Pieces chart to find the total area of the shape. For the sample shape in Question 1, the area is 8 square inches.

Name _____ Date _____

Make and Measure

Homework

Cut out the tangram pieces. Choose only 5 of the pieces and make a design. Glue it onto another piece of paper. Then answer the questions below.

1. What is the area of your design?

2. How did you find the area of your design?

1 square inch

Copyright © Kendall Hunt Publishing Company

Tangrams SAB • Grade 3 • Unit 11 • Lesson 2 423

Student Activity Book **- Page 423**

Copyright © Kendall Hunt Publishing Company