Name _____ Date _____

Check-In: Questions 5–8

5.

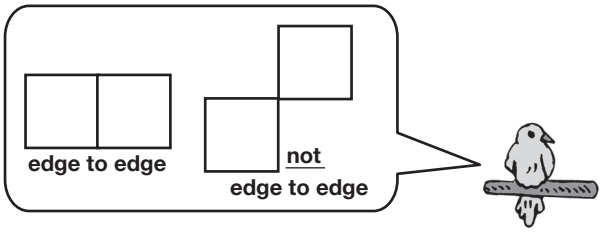

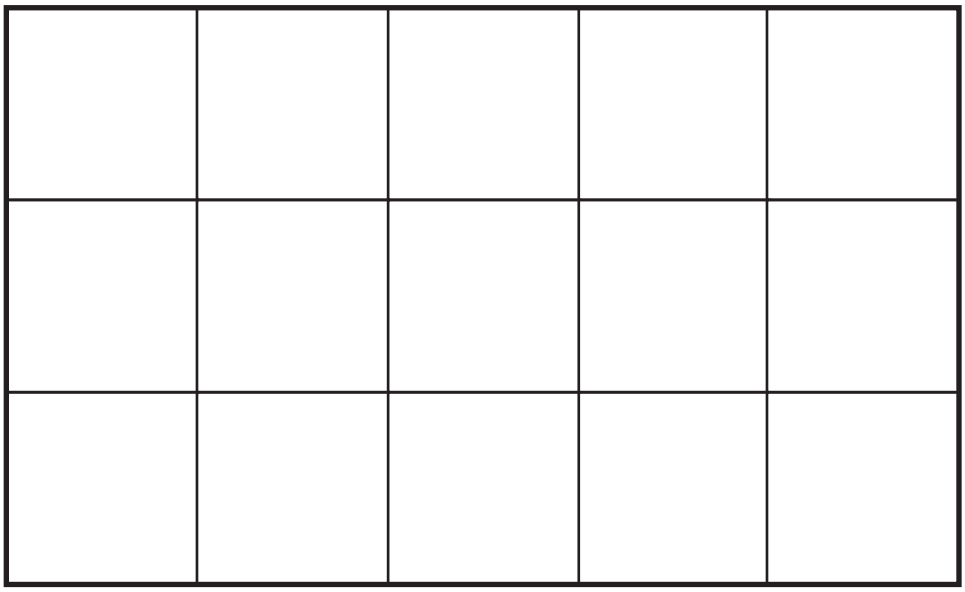

Use 8 square-inch tiles to make and draw a shape that is <u>not a rectangle</u>. Put the tiles together edge to edge. Find the area and perimeter.

Area: _____

Perimeter: _____

6.

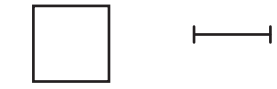

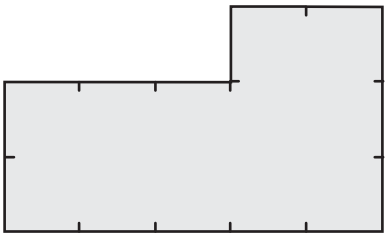

Find the area and the perimeter of the shape below. Draw the lines in if it helps you.

Area: _____

Perimeter: _____

Copyright © Kendall Hunt Publishing Company

Name _____ Date _____

7. Use 8 square-inch tiles to make and draw a rectangular shape. Put the tiles together edge to edge. Find the area and perimeter.

Area: _____

Perimeter: _____

8. Compare the two shapes you made in Questions 5 and 6. What is the same? What is different?

_____

_____

_____

Copyright © Kendall Hunt Publishing Company

Measuring Area and Perimeter Check-In: Questions 5–8 Feedback Box	**Expectation**	**Check In**	**Comments**
Make shapes with a given area. [Q# 5 and 7]	5		
Find the perimeter:	6		
• of a rectangle. [Q# 7]			
• of an irregular shape. [Q# 5 and 6]			
Find the area:	7		
• of a rectangle. [Q# 7]			
• of an irregular shape. [Q# 5 and 6]			