Name _____ Date _____

Check-In: Questions 5–8

5.

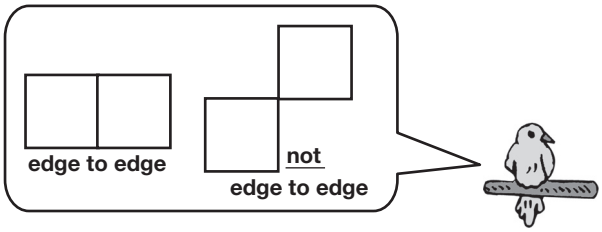

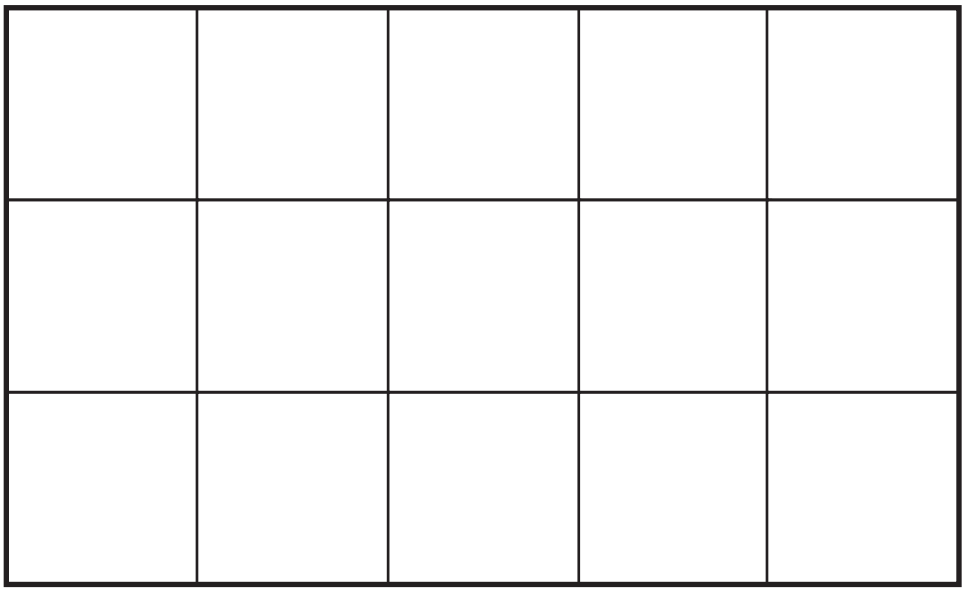

Use 8 square-inch tiles to make and draw a shape that is <u>not a rectangle</u>. Put the tiles together edge to edge. Find the area and perimeter.

Area: _____

Perimeter: _____

6.

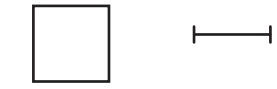

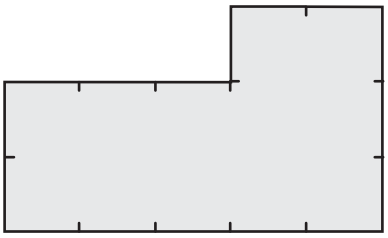

Find the area and the perimeter of the shape below. Draw the lines in if it helps you.

Area: _____

Perimeter: _____

Copyright © Kendall Hunt Publishing Company