Name _____ Date _____

2. Rhonda made 267 pieces of candy. Her work got smudged also. For each problem:

- Write the missing information in the gray areas using base-ten shorthand and the *Base-Ten Recording Sheet*.
- Write a number sentence to match the pieces.

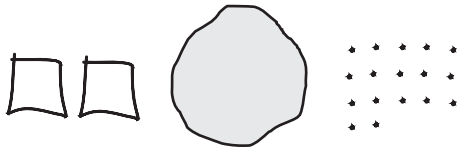

A. Here is one way to make 267.

_____

Base-Ten Recording Sheet

1000s	100s	10s	1s
	2		17

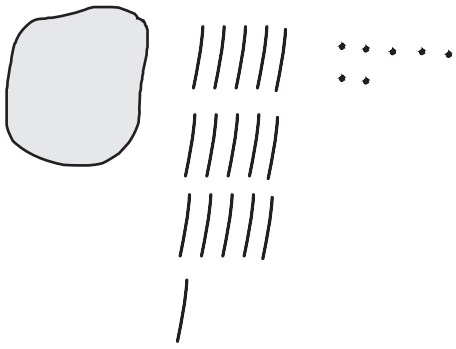

B. Here is another way to show 267.

_____

Base-Ten Recording Sheet

1000s	100s	10s	1s
		16	7

Copyright © Kendall Hunt Publishing Company