Name _____ Date _____

Number	Representations
D. $2\frac{5}{6}$	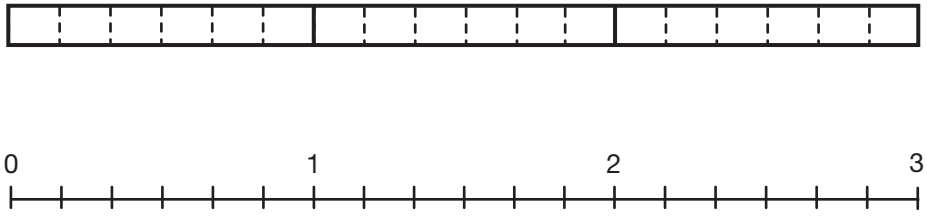
E. $\frac{10}{5}$	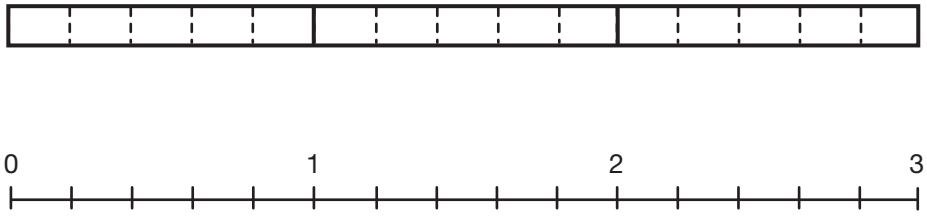
F. $2\frac{1}{2}$	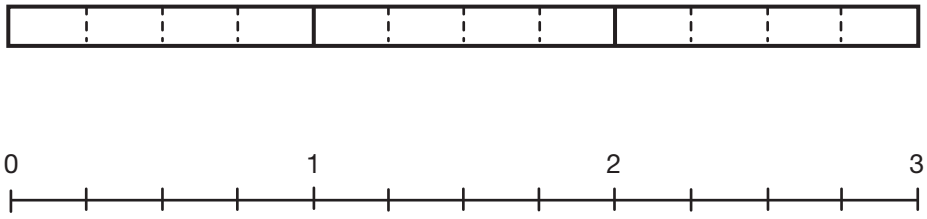

Representing Fractions Feedback Box	**Expectation**	**Check In**	**Comments**
Represent fractions using fraction strips.	E1		
Locate fractions on a number line.	E1		
Represent fractions greater than one using number lines and fraction strips.	E5		

Copyright © Kendall Hunt Publishing Company