Copyright © Kendall Hunt Publishing Company

Name _____ Date _____

Fraction Representations Chart

Homework

Fill in each column so that each fraction is shown four different ways. The first is an example.

	Fraction	Circle	Strip	Number Line
Ex.	$\frac{1}{6}$	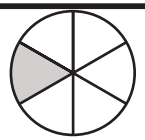	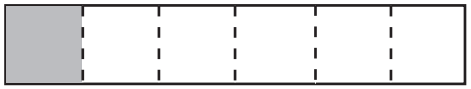	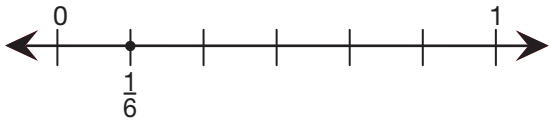
1. A.	$\frac{2}{6}$	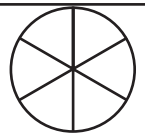	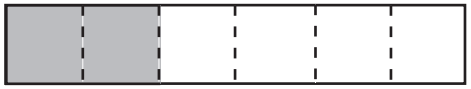	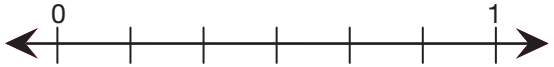
B.		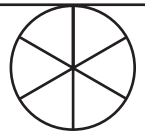	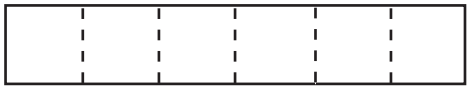	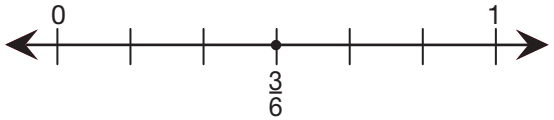
C.	$\frac{4}{6}$	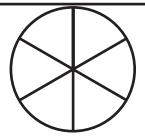	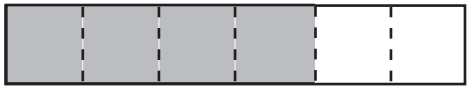	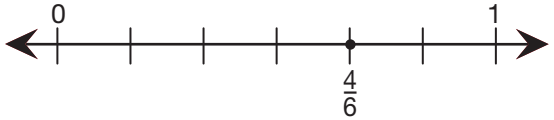
D.		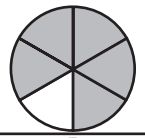	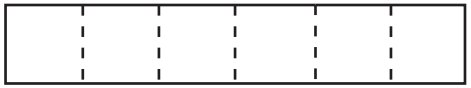	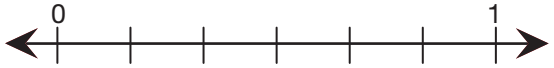
E.		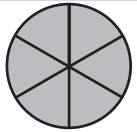	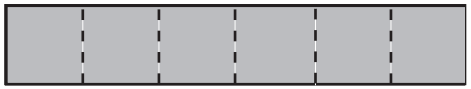	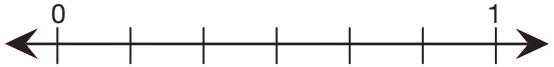

Name _____ Date _____

Fill in each column so that each fraction is shown four different ways.

2. A.	$\frac{1}{3}$			0 1
B.				0 1 $\frac{2}{3}$
C.				0 1
3. A.				0 1 $\frac{1}{5}$
B.	$\frac{2}{5}$			0 1
C.				0 1
D.				0 1 $\frac{4}{5}$
E.	$\frac{5}{5}$			0 1

Copyright © Kendall Hunt Publishing Company

Copyright © Kendall Hunt Publishing Company

Name _____ Date _____

Fill in each column so that each fraction is shown four different ways.

4. A.				0 1
B.	$\frac{2}{12}$			0 1
C.				0 1 $\frac{3}{12}$
D.				0 1 $\frac{4}{12}$
E.	$\frac{5}{12}$			0 1
F.	$\frac{6}{12}$			0 1

Name _____ Date _____

Fill in each column so that each fraction is shown four different ways.

4. G.				0 1 $\frac{7}{12}$
H.				0 1
I.	$\frac{9}{12}$			0 1
J.	$\frac{10}{12}$			0 1 $\frac{10}{12}$
K.				0 1
L.	$\frac{12}{12}$			0 1

Copyright © Kendall Hunt Publishing Company