Name _____ Date _____

Fill in each column so that each fraction is shown four different ways.

2. A.	$\frac{1}{3}$			0 1
B.				0 1 $\frac{2}{3}$
C.				0 1
3. A.				0 1 $\frac{1}{5}$
B.	$\frac{2}{5}$			0 1
C.				0 1
D.				0 1 $\frac{4}{5}$
E.	$\frac{5}{5}$			0 1

Copyright © Kendall Hunt Publishing Company