Name _____ Date _____

Multiply on Number Lines

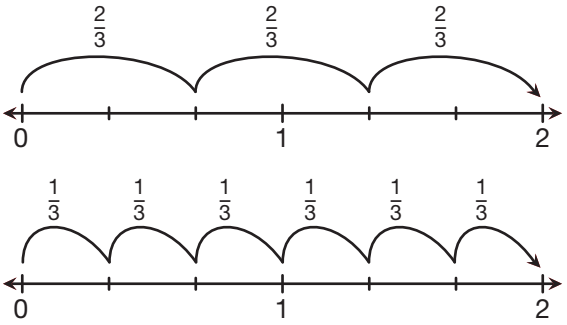

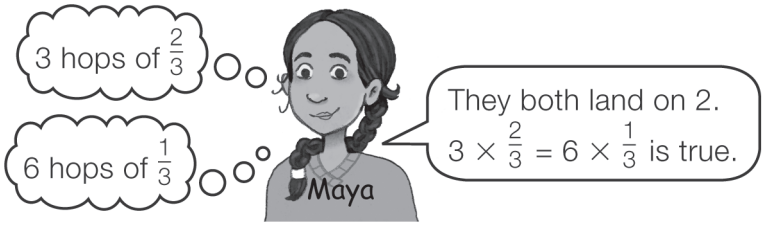

Maya used number lines to check if the following number sentence is true.

$$3 \times \frac{2}{3} = 6 \times \frac{1}{3}$$

Use number lines to decide if each number sentence is true. Circle the true number sentences.

1.

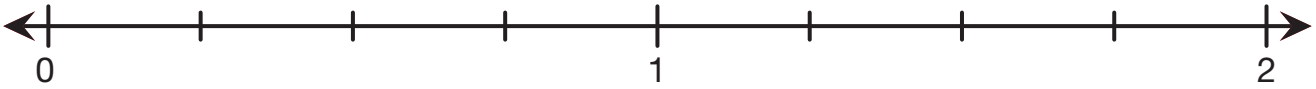

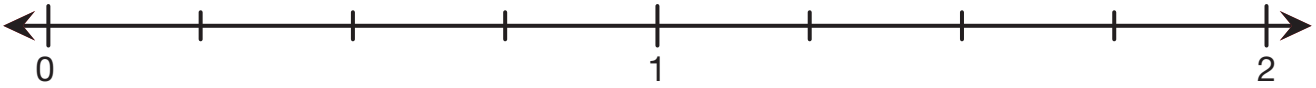

$2 \times \frac{2}{4} = 4 \times \frac{1}{4}$

2.

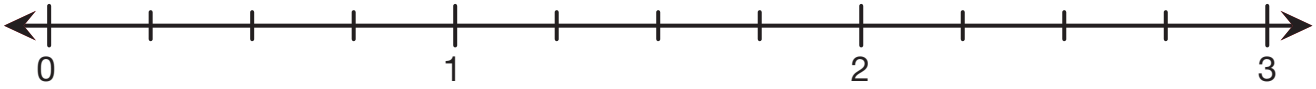

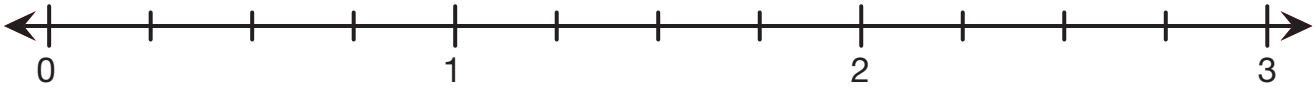

$4 \times \frac{3}{4} = 7 \times \frac{1}{4}$

Copyright © Kendall Hunt Publishing Company

Name _____ Date _____

3.

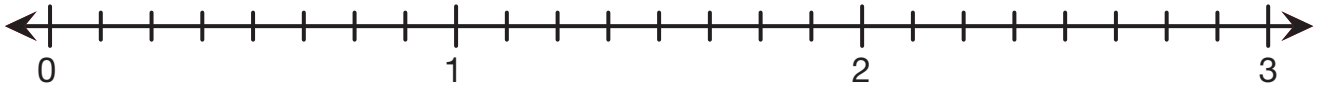

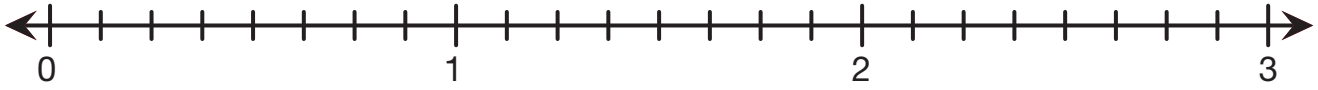

$2 \times \frac{3}{8} = 6 \times \frac{1}{8}$

4.

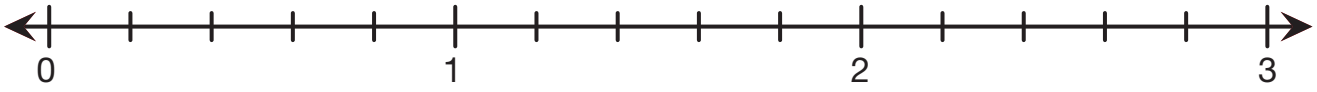

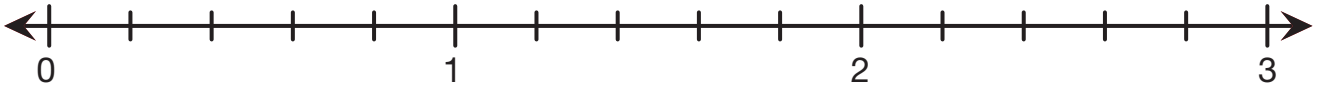

$5 \times \frac{3}{5} = 8 \times \frac{1}{5}$

5.

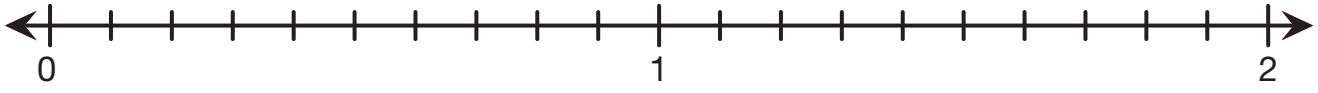

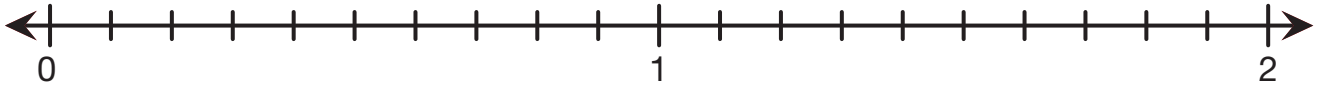

$5 \times \frac{3}{10} = 15 \times \frac{1}{10}$

6. Look at the number sentences that are not true. Change the number sentence so it is true.

Copyright © Kendall Hunt Publishing Company