Name _____ Date _____

3.

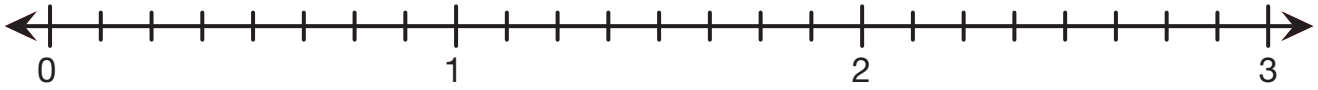

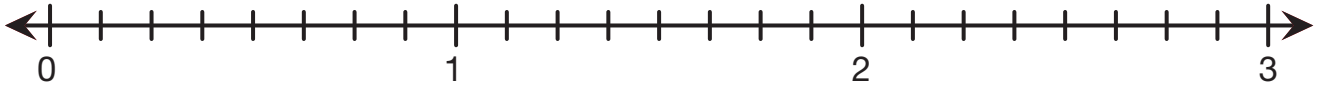

$2 \times \frac{3}{8} = 6 \times \frac{1}{8}$

4.

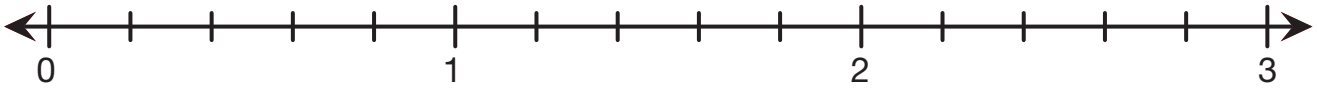

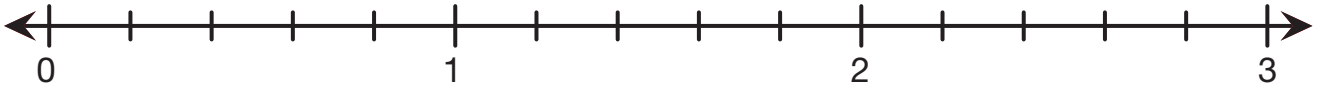

$5 \times \frac{3}{5} = 8 \times \frac{1}{5}$

5.

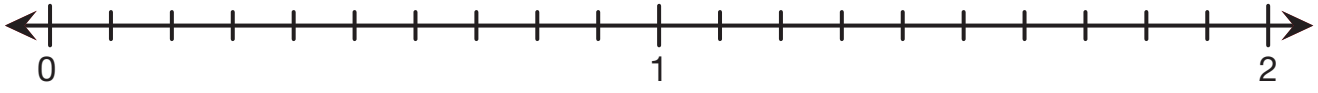

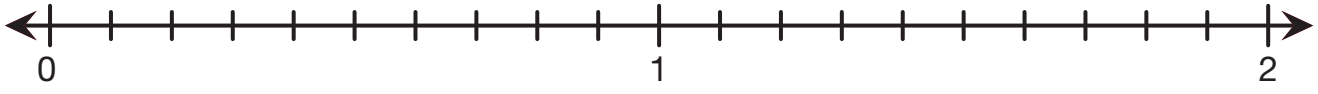

$5 \times \frac{3}{10} = 15 \times \frac{1}{10}$

6. Look at the number sentences that are not true. Change the number sentence so it is true.

Copyright © Kendall Hunt Publishing Company