Name _____ Date _____

3.

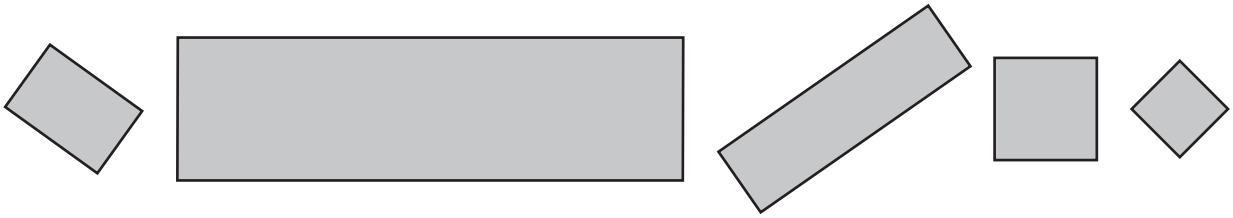

Each of these shapes is a **rectangle**.

None of these shapes is a rectangle:

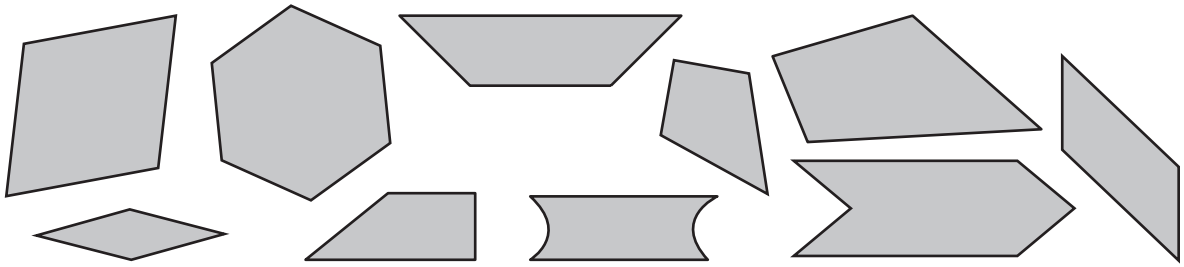

A. Circle each shape below that is a rectangle.

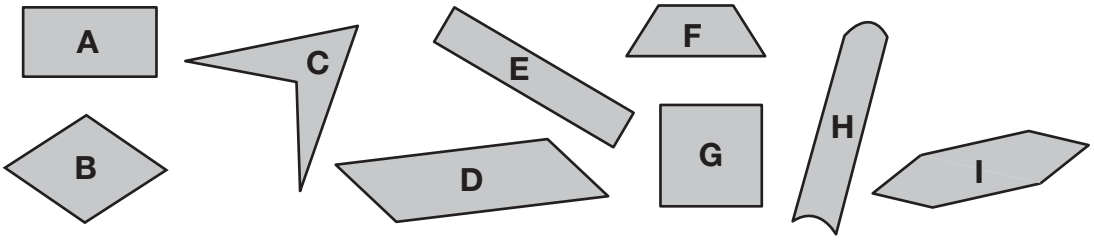

B. List properties of rectangles.

C. Explain why Shape D is or is not a rectangle.

D. Make a rectangle. Use 2 or more different Power Polygons™. Draw the outside edges of the shape.

Copyright © Kendall Hunt Publishing Company