Name _____ Date _____

4.

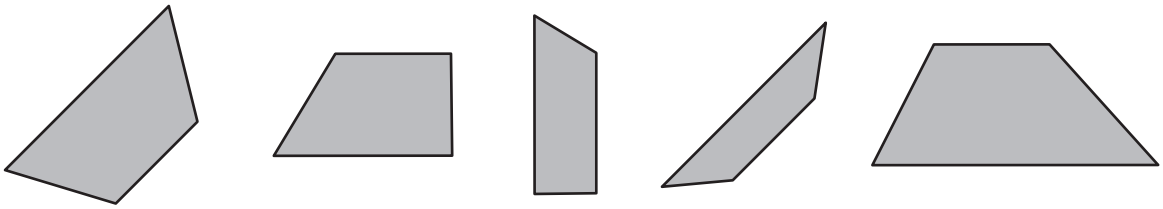

Each of these shapes is a **trapezoid**.

None of these shapes is a trapezoid:

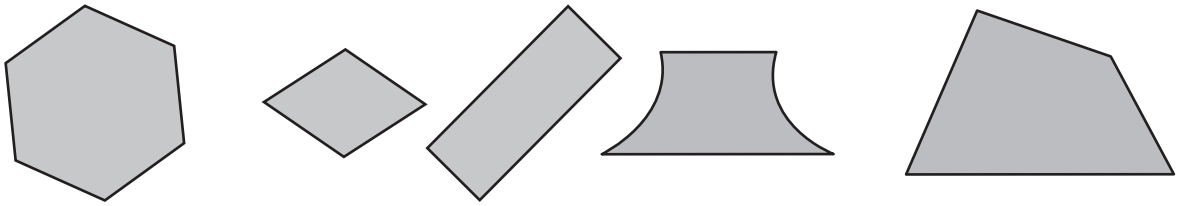

A. Circle each shape below that is a trapezoid.

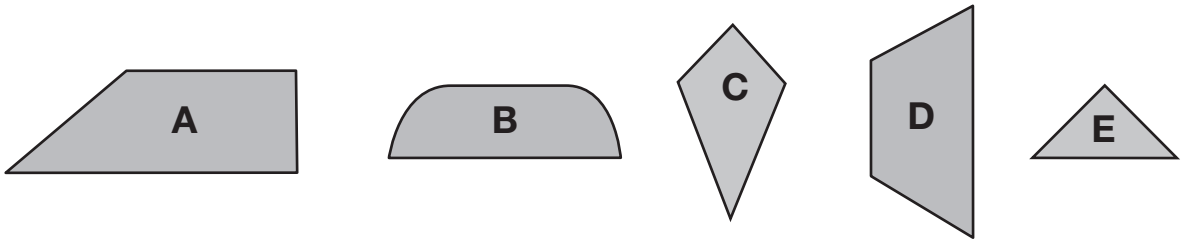

B. List properties of trapezoids.

C. Explain why Shape A is or is not a trapezoid.

D. Make a trapezoid. Use 2 or more different Power Polygons™.
Draw the outside edges of the shape.

Copyright © Kendall Hunt Publishing Company