Name _____ Date _____

# Showing Decimals

**Complete the missing information to show the fraction in each box below in many ways. The first one is an example. Use the *Writing Numbers in Words* page in the *Student Guide* Reference section.**

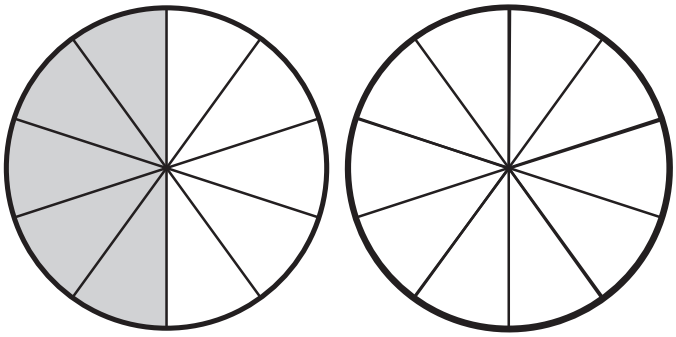

**Example**

0.5
decimal fraction

$\frac{5}{10}$ or $\frac{1}{2}$
common fraction

five-tenths
words

The red circle is the unit whole.

drawing

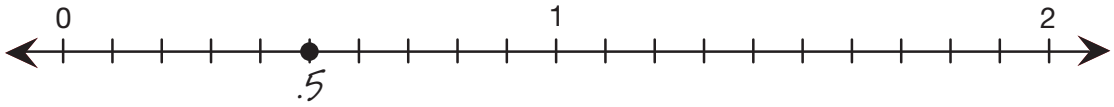


**1.**

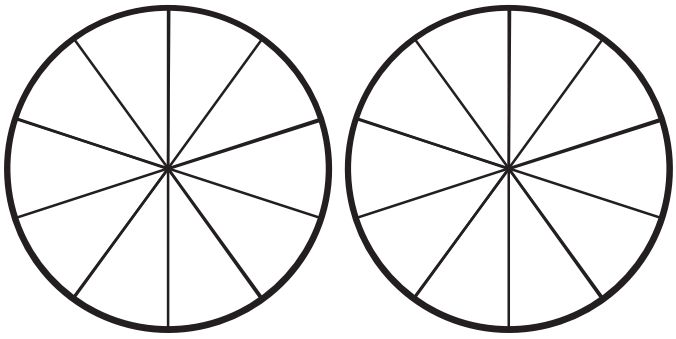

_____
decimal fraction

_____
common fraction

one and one-half
words

The red circle is the unit whole.

drawing

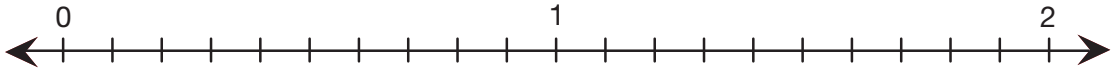


Copyright © Kendall Hunt Publishing Company