Name _____ Date _____

14.

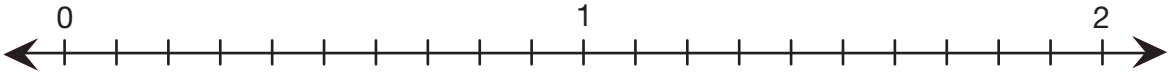

1.8
_____
decimal fraction

_____
common fraction

_____
words

The _____ is one whole.

Make your own drawing.

15.

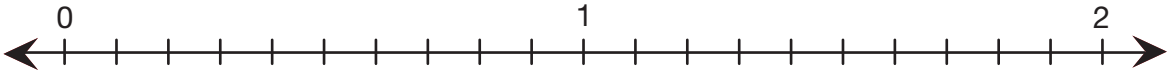

Use Questions 1–7 to put the following numbers on the number line below: $\frac{1}{2}$, 1.5, $\frac{2}{5}$, 1.2, 0.9, 1.0, 0.4.

16. Use <, >, or = to make the number sentences below true. Use the number line in Question 15 to help you.

A. 1.5 ◯ $1\frac{1}{2}$ **B.** $\frac{2}{5}$ ◯ 0.9 **C.** 1.2 ◯ 0.9

17.

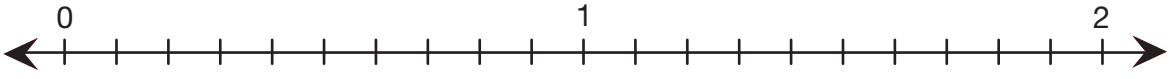

Use Questions 8–11 to put the following numbers on the number line below: 1.7, $1\frac{3}{10}$, 1.6, 0.7.

18. Use <, >, or = to make the number sentences below true. Use the number line in Question 17 to help you.

A. 1.7 ◯ $1\frac{3}{10}$ **B.** 0.7 ◯ 1.7 **C.** 1.7 ◯ 1.6

Copyright © Kendall Hunt Publishing Company